Grade 3 Time Worksheet

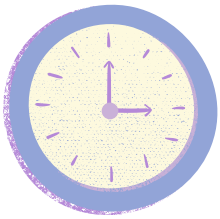

Elapsed time – forward and backwards (5 minute increments)

Draw the clock hands to show the time it was or will be.

1.

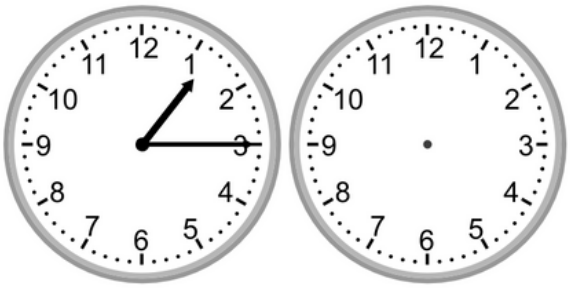

What time was it 2 hours 5 minutes ago?

2.

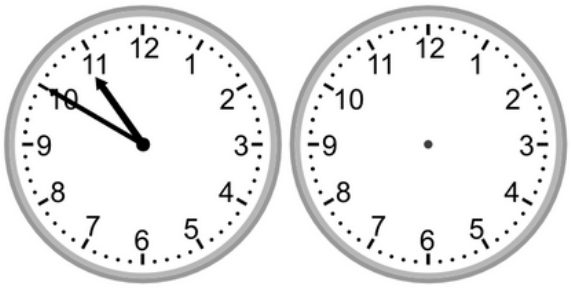

What time will it be in 4 hours 30 minutes?

3.

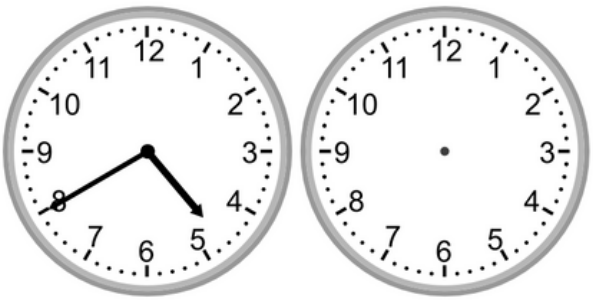

What time was it 4 hours 20 minutes ago?

4.

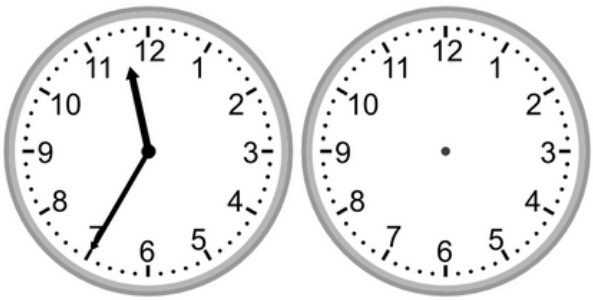

What time was it 3 hours 30 minutes ago?

5.

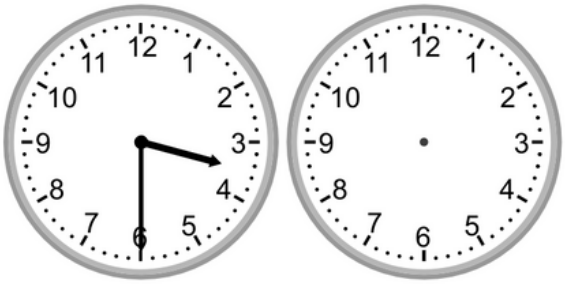

What time was it 1 hour 20 minutes ago?

6.

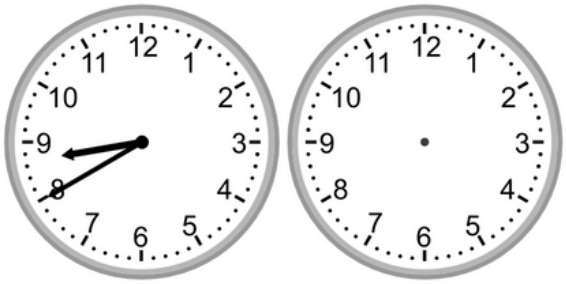

What time was it 5 hours 50 minutes ago?

Grade 3 Time Worksheet

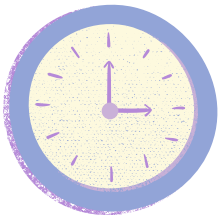

Elapsed time – forward and backwards (5 minute increments)

Draw the clock hands to show the time it was or will be.

1.

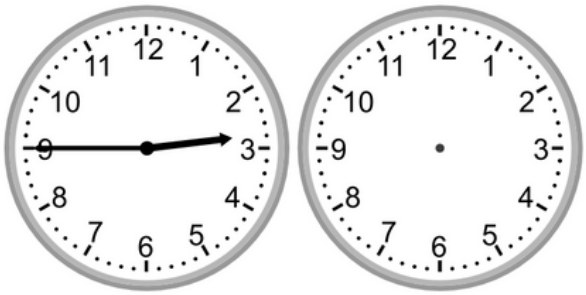

What time will it be in 3 hours 15 minutes?

2.

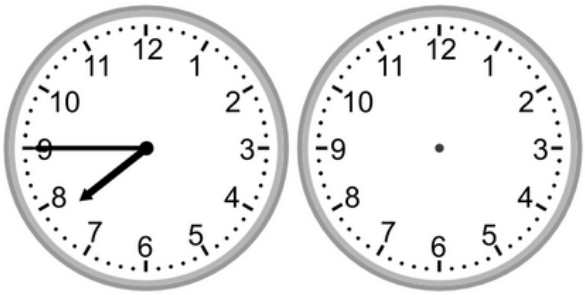

What time was it 2 hours 55 minutes ago?

3.

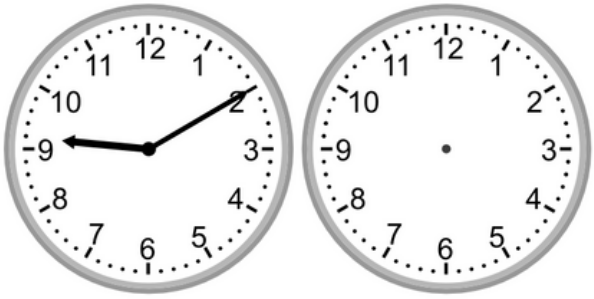

What time was it 5 hours 40 minutes ago?

4.

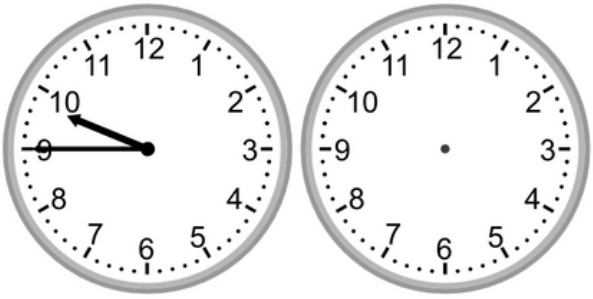

What time will it be in 1 hour 5 minutes?

5.

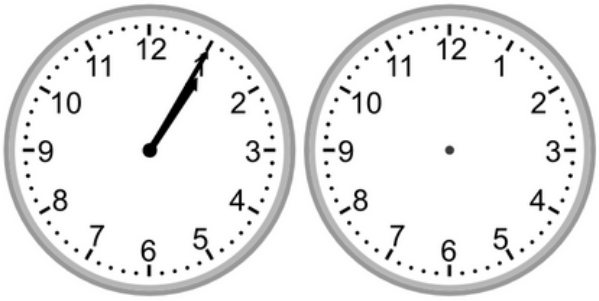

What time will it be in 5 hours 35 minutes?

6.

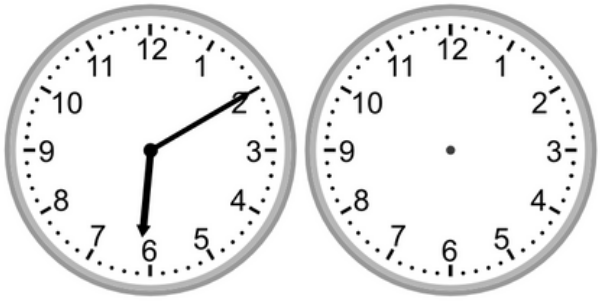

What time will it be in 1 hour 30 minutes?

Grade 3 Time Worksheet

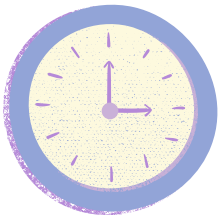

Elapsed time – forward and backwards (5 minute increments)

Draw the clock hands to show the time it was or will be.

1.

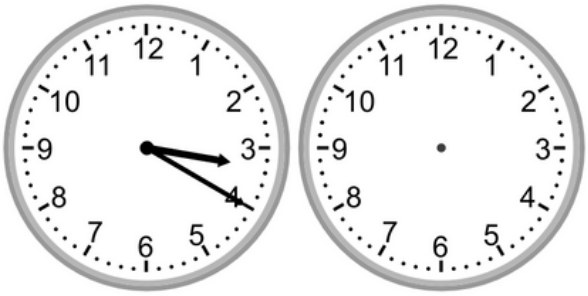

What time was it 3 hours 25 minutes ago?

2.

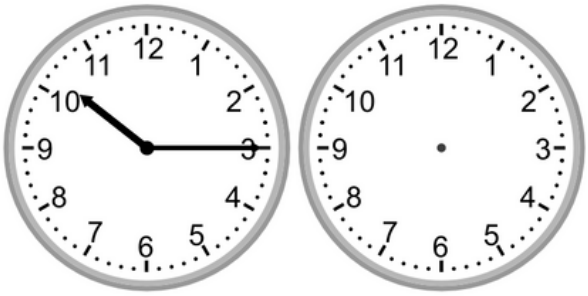

What time was it 4 hours 40 minutes ago?

3.

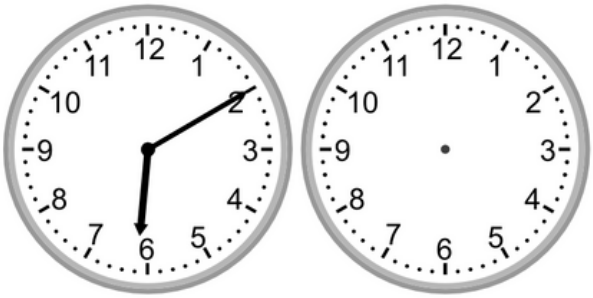

What time was it 3 hours 10 minutes ago?

4.

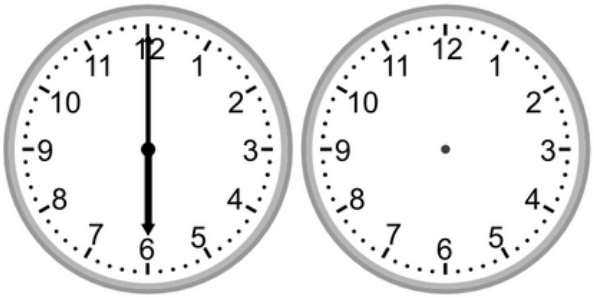

What time will it be in 4 hours?

5.

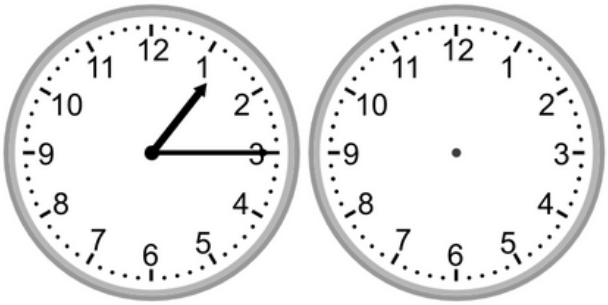

What time will it be in 3 hours 35 minutes?

6.

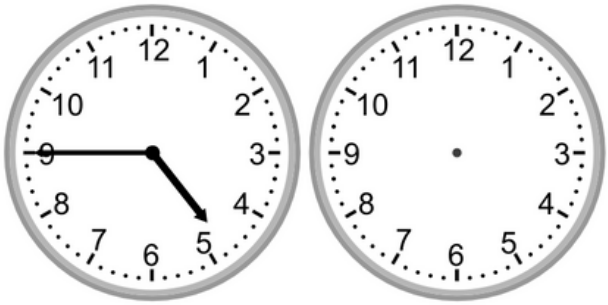

What time was it 5 hours 40 minutes ago?

Grade 3 Time Worksheet

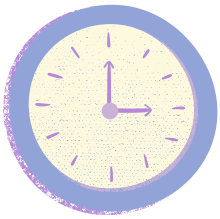

Elapsed time – forward and backwards (5 minute increments)

Draw the clock hands to show the time it was or will be.

1.

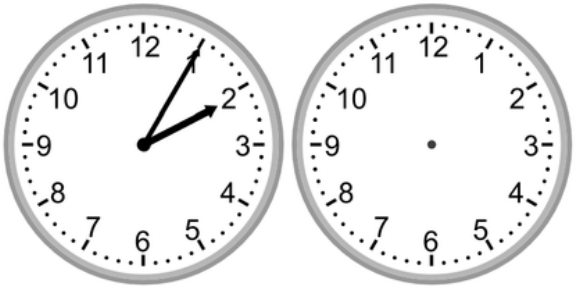

What time was it 4 hours 45 minutes ago?

2.

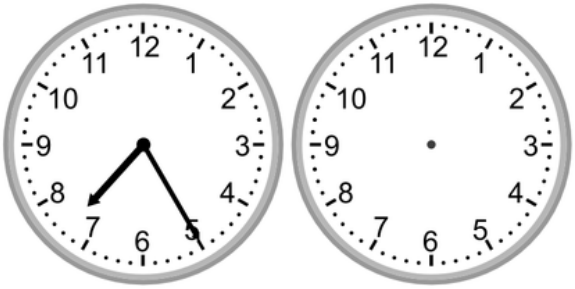

What time will it be in 2 hours 30 minutes?

3.

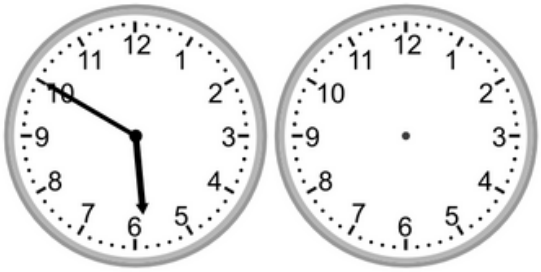

What time was it 1 hour ago?

4.

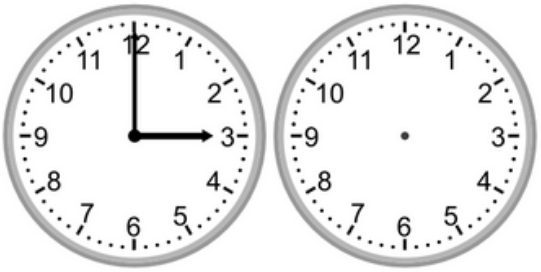

What time was it 2 hours 50 minutes ago?

5.

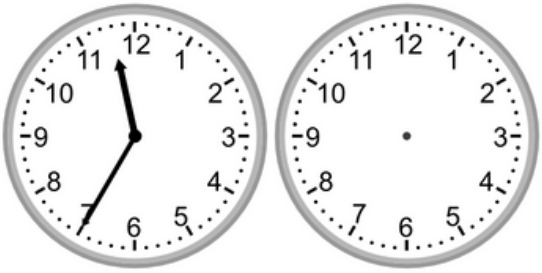

What time will it be in 2 hours 15 minutes?

6.

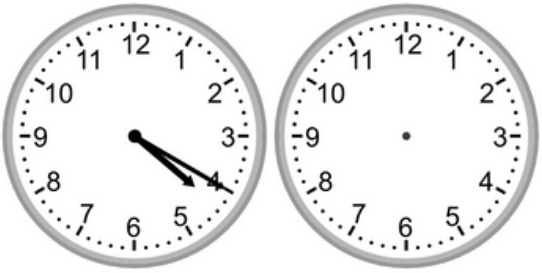

What time will it be in 4 hours 10 minutes?

Grade 3 Time Worksheet

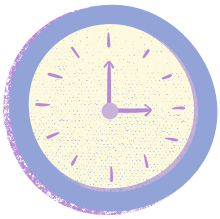

Elapsed time – forward and backwards (5 minute increments)

Draw the clock hands to show the time it was or will be.

1.

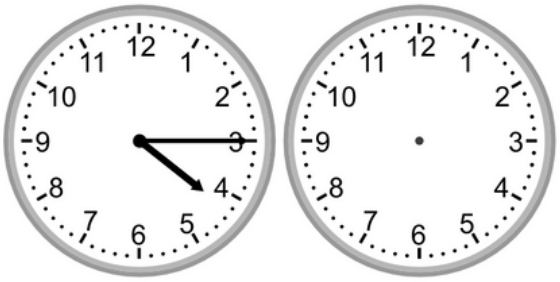

What time will it be in 2 hours?

2.

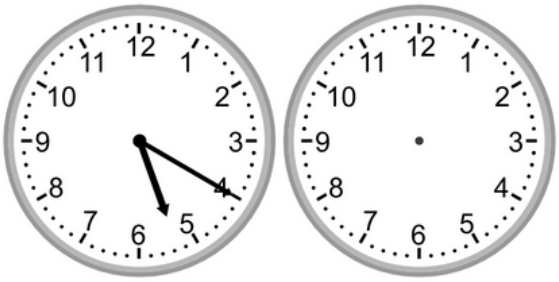

What time will it be in 2 hours 25 minutes?

3.

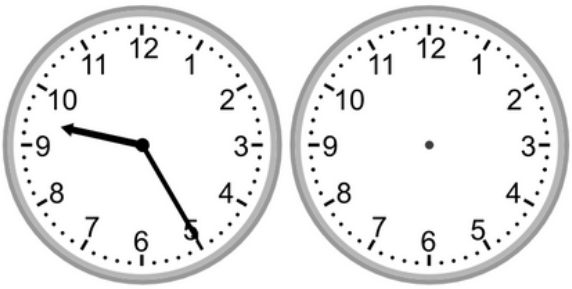

What time will it be in 4 hours 55 minutes?

4.

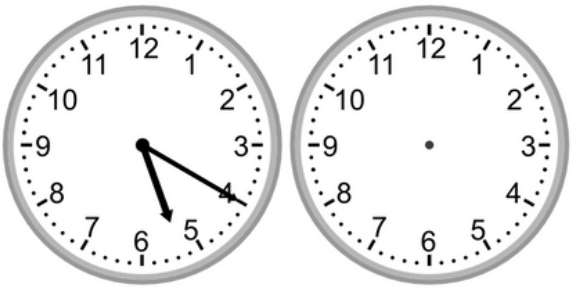

What time was it 2 hours ago?

5.

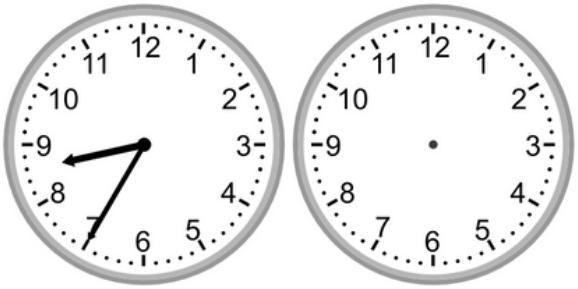

What time will it be in 4 hours 15 minutes?

6.

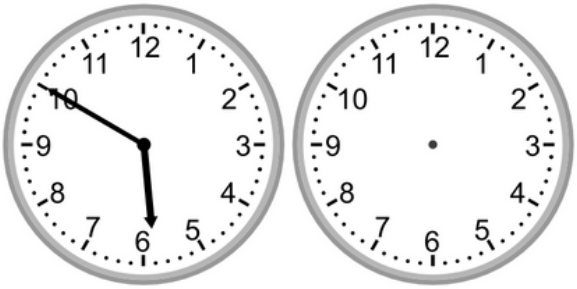

What time will it be in 1 hour?

Grade 3 Time Worksheet

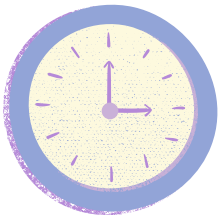

Elapsed time – forward and backwards (5 minute increments)

Draw the clock hands to show the time it was or will be.

1.

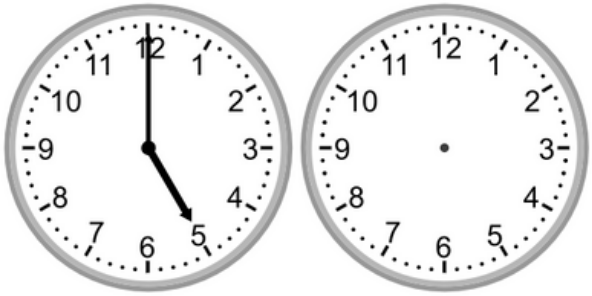

What time was it 5 hours 25 minutes ago?

2.

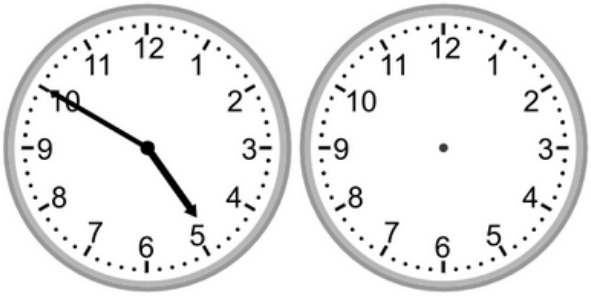

What time will it be in 4 hours 10 minutes?

3.

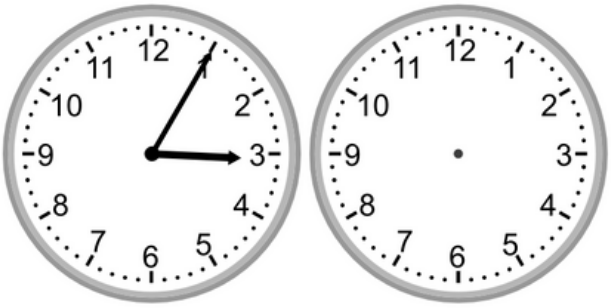

What time will it be in 2 hours 20 minutes?

4.

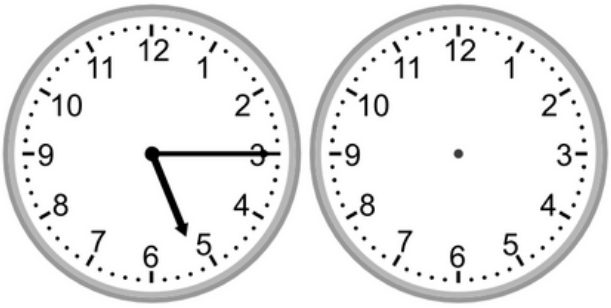

What time will it be in 4 hours 20 minutes?

5.

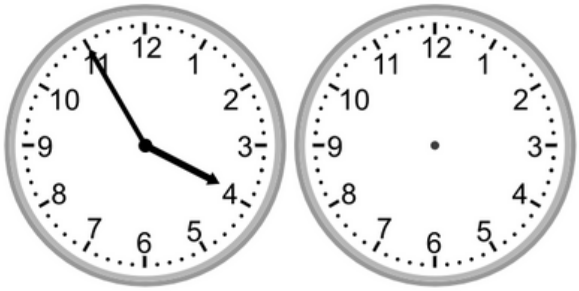

What time will it be in 4 hours 35 minutes?

6.

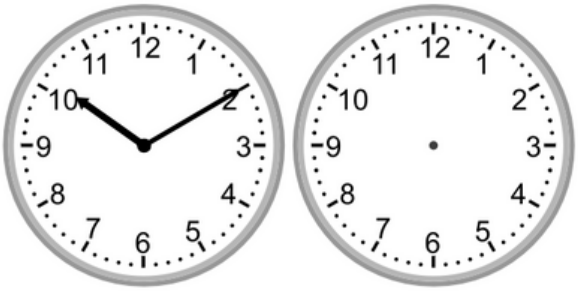

What time was it 1 hour 5 minutes ago?