Grade 3 Time Worksheet

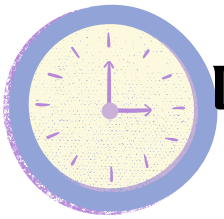

Elapsed time – forward and backwards (1 minute increments)

Draw the clock hands to show the time it was or will be.

1.

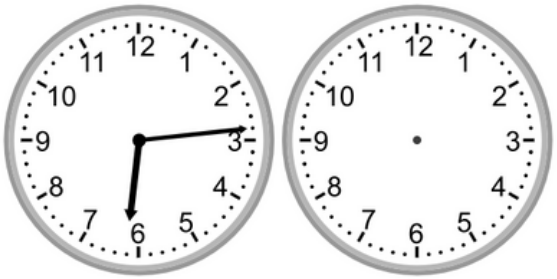

What time was it 1 hour 3 minutes ago?

2.

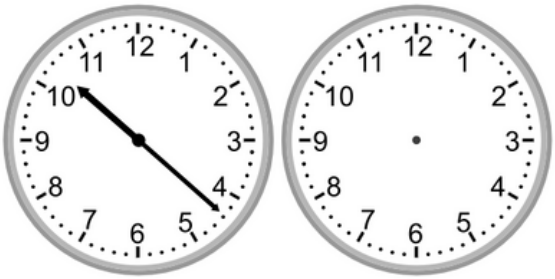

What time will it be in 1 hour 26 minutes?

3.

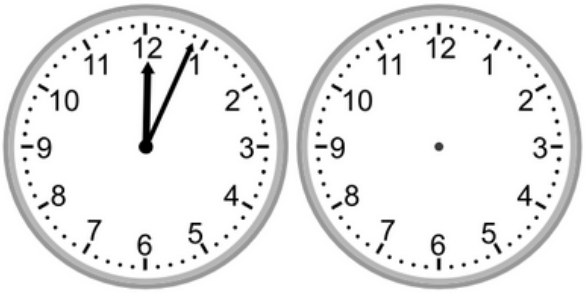

What time was it 2 hours 4 minutes ago?

4.

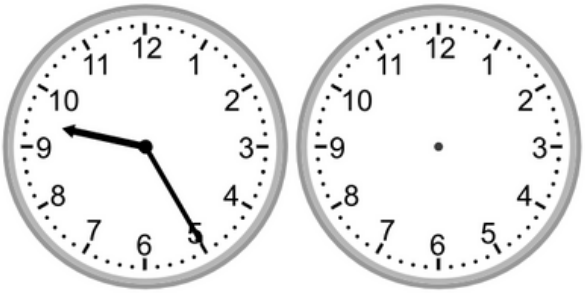

What time will it be in 4 hours 40 minutes?

5.

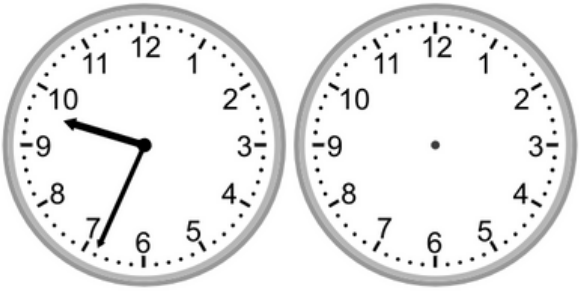

What time will it be in 1 hour 9 minutes?

6.

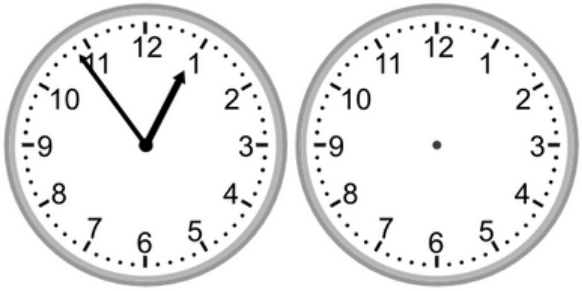

What time will it be in 4 hours 13 minutes?

Grade 3 Time Worksheet

Elapsed time – forward and backwards (1 minute increments)

Draw the clock hands to show the time it was or will be.

1.

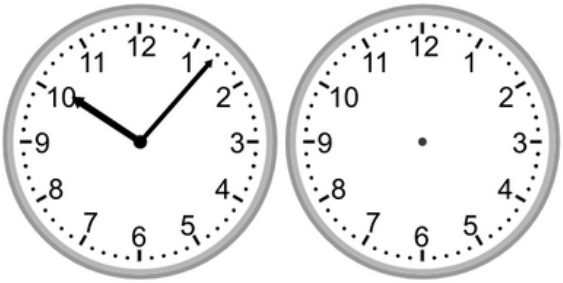

What time was it 3 hours 2 minutes ago?

2.

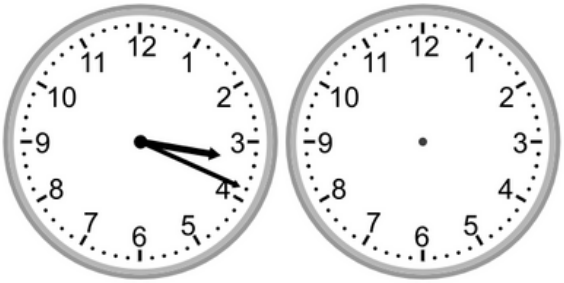

What time will it be in 3 hours 51 minutes?

3.

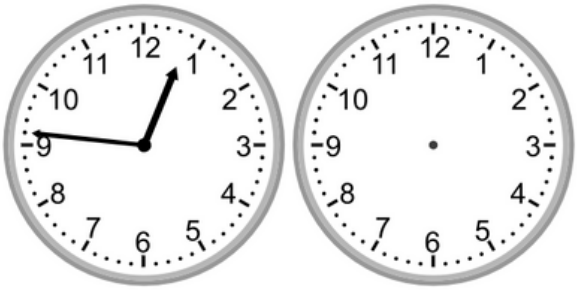

What time was it 4 hours 49 minutes ago?

4.

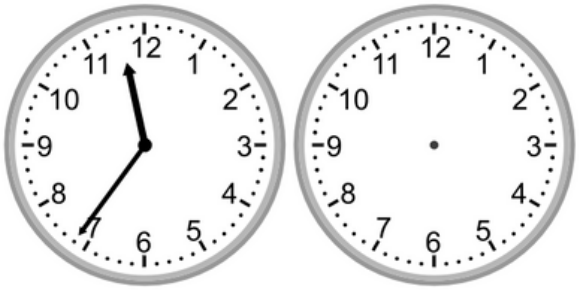

What time will it be in 3 hours 36 minutes?

5.

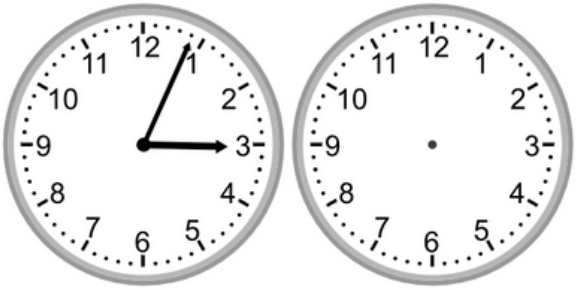

What time was it 3 hours 56 minutes ago?

6.

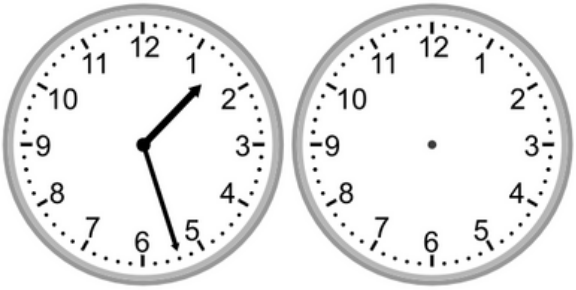

What time will it be in 5 hours 27 minutes?

Grade 3 Time Worksheet

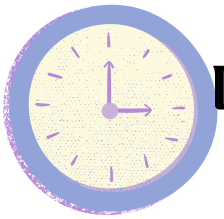

Elapsed time – forward and backwards (1 minute increments)

Draw the clock hands to show the time it was or will be.

1.

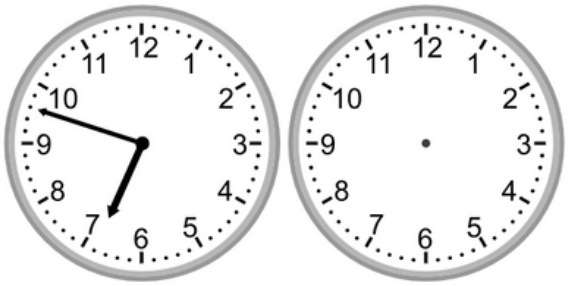

What time will it be in 4 hours 7 minutes?

2.

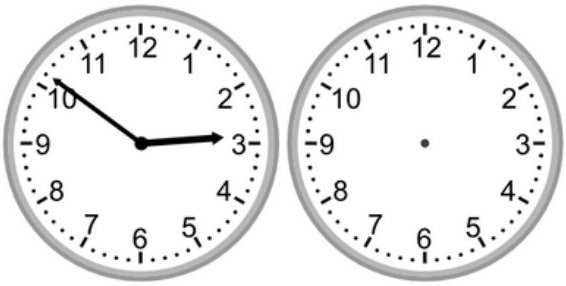

What time was it 2 hours 46 minutes ago?

3.

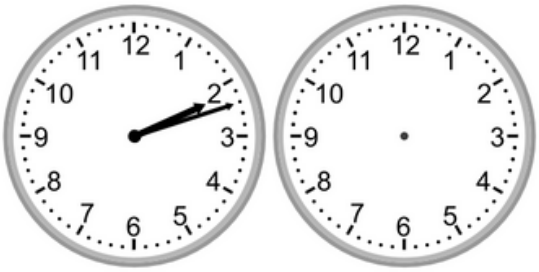

What time was it 3 hours 21 minutes ago?

4.

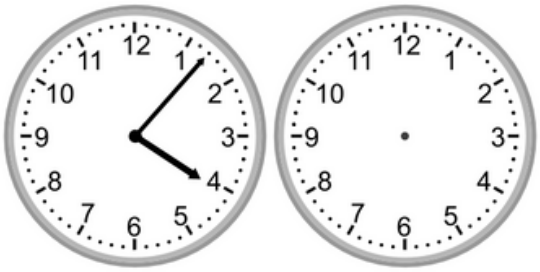

What time will it be in 1 hour 33 minutes?

5.

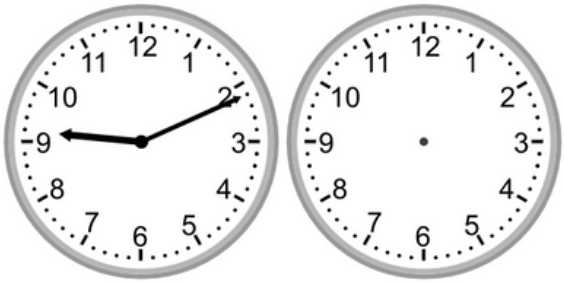

What time will it be in 3 hours 24 minutes?

6.

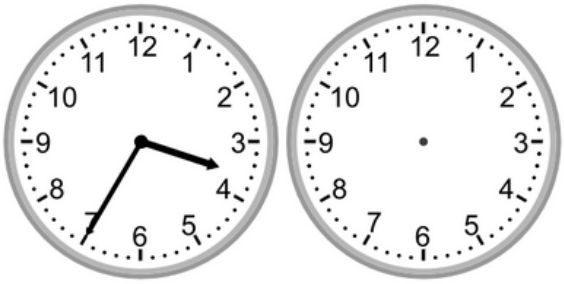

What time was it 1 hour 49 minutes ago?

Grade 3 Time Worksheet

Elapsed time – forward and backwards (1 minute increments)

Draw the clock hands to show the time it was or will be.

1.

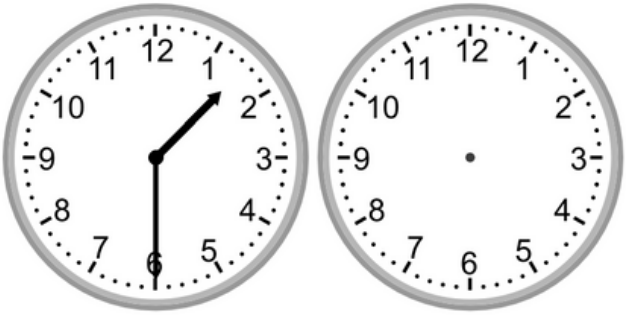

What time will it be in 1 hour 38 minutes?

2.

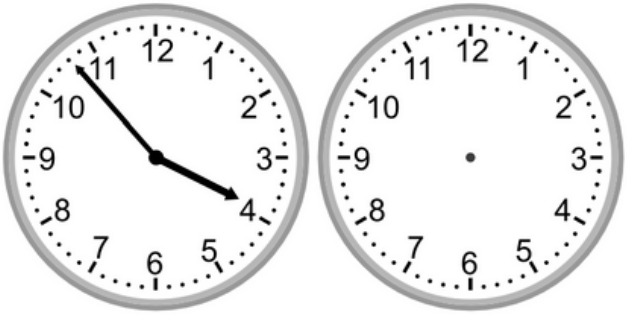

What time will it be in 1 hour 8 minutes?

3.

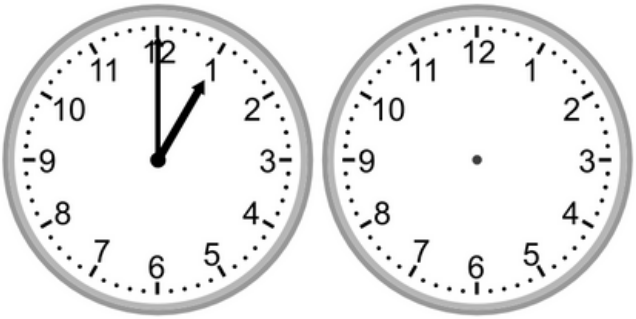

What time was it 1 hour 10 minutes ago?

4.

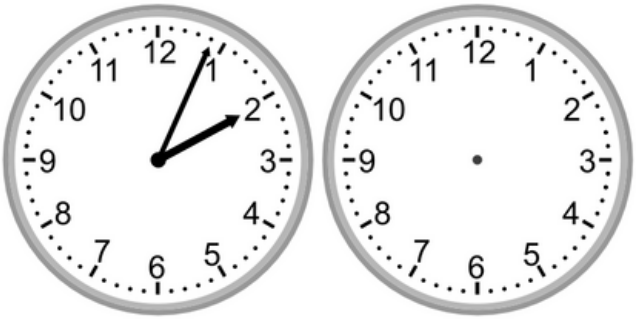

What time will it be in 1 hour 11 minutes?

5.

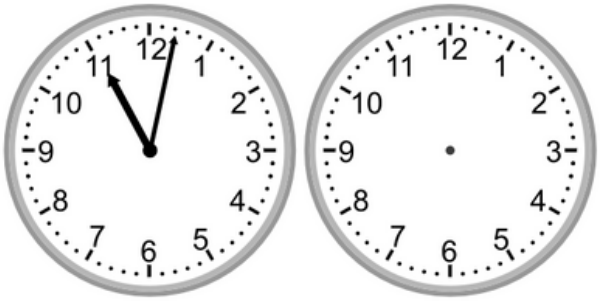

What time will it be in 5 hours 24 minutes?

6.

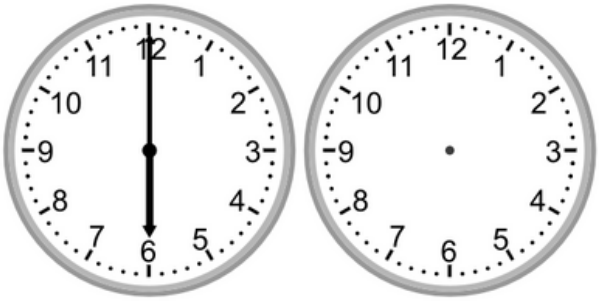

What time will it be in 5 hours 58 minutes?

Grade 3 Time Worksheet

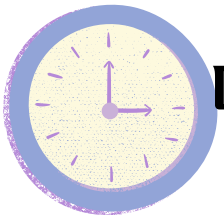

Elapsed time – forward and backwards (1 minute increments)

Draw the clock hands to show the time it was or will be.

1.

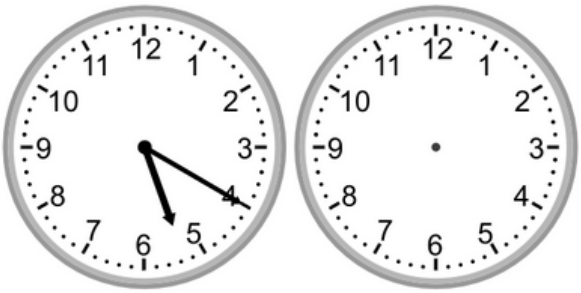

What time was it 1 hour 38 minutes ago?

2.

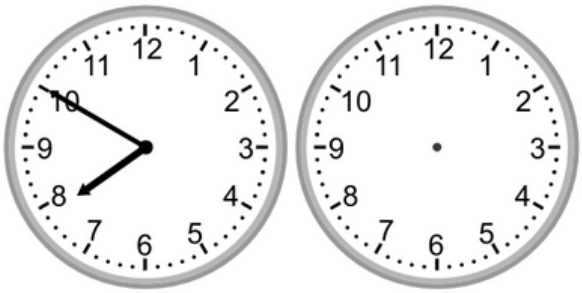

What time was it 2 hours 14 minutes ago?

3.

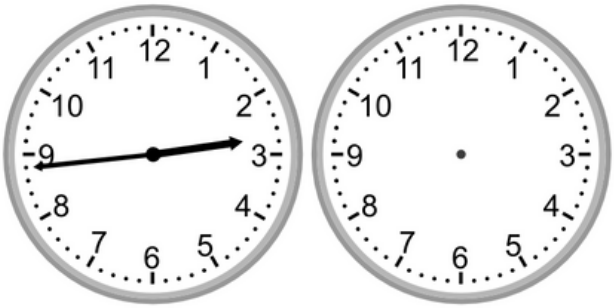

What time was it 4 hours 27 minutes ago?

4.

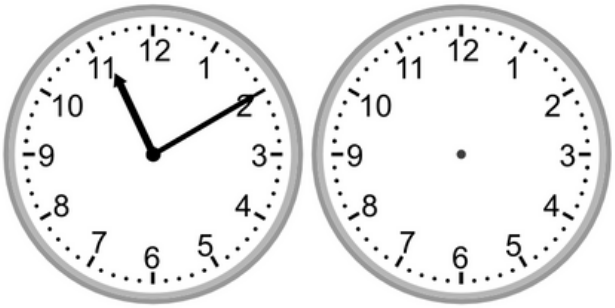

What time was it 3 hours 46 minutes ago?

5.

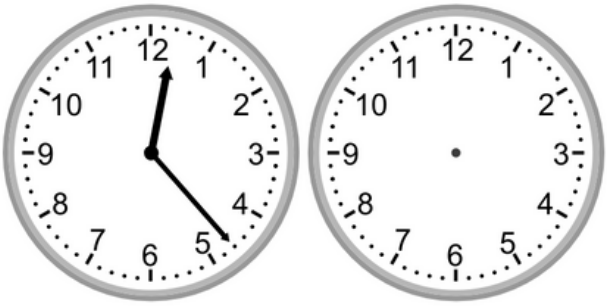

What time was it 5 hours 55 minutes ago?

6.

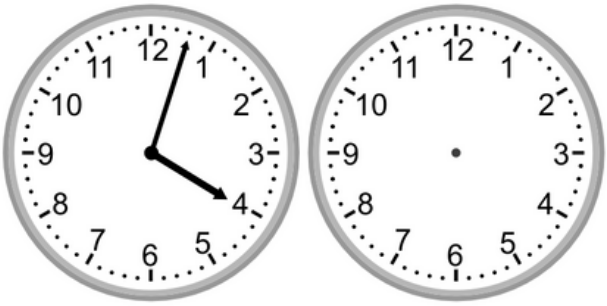

What time will it be in 1 hour 59 minutes?

Grade 3 Time Worksheet

Elapsed time – forward and backwards (1 minute increments)

Draw the clock hands to show the time it was or will be.

1.

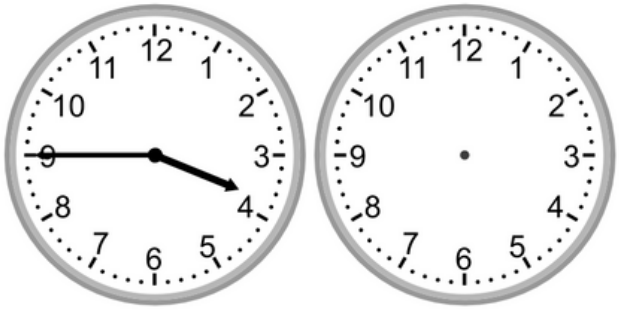

What time will it be in 2 hours 24 minutes?

2.

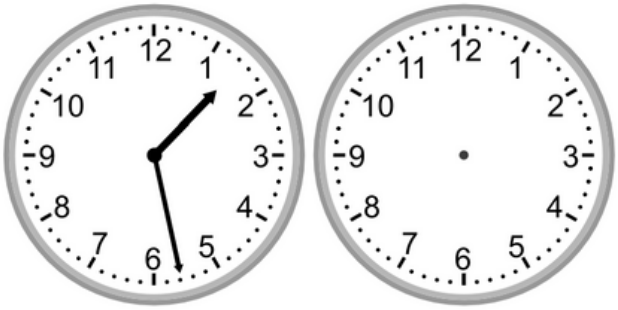

What time will it be in 2 hours 55 minutes?

3.

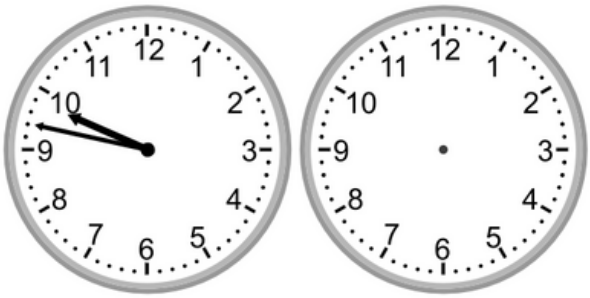

What time was it 2 hours 15 minutes ago?

4.

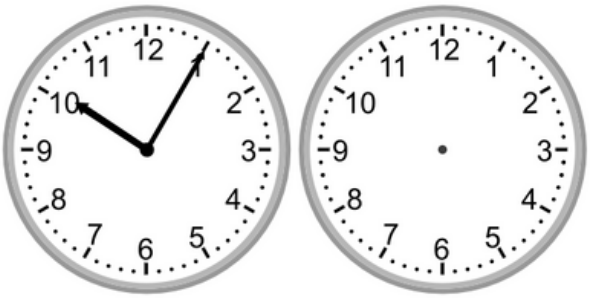

What time will it be in 3 hours 5 minutes?

5.

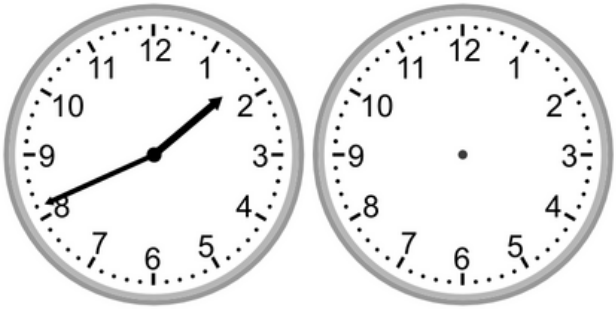

What time was it 4 hours 47 minutes ago?

6.

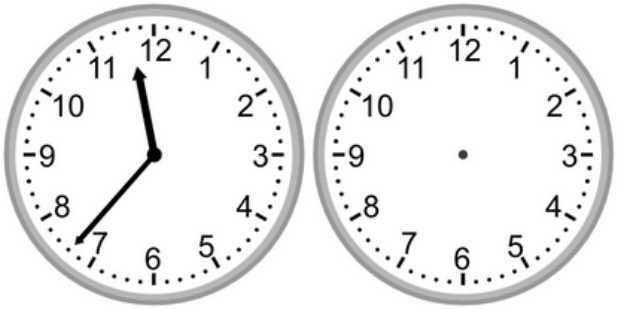

What time was it 4 hours 54 minutes ago?