Grade 2 Fractions Worksheet

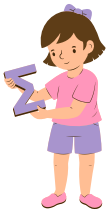

Writing fractions from numerators and denominators

Write the fractions in the first column.

Fraction		Numerator	Denominator
	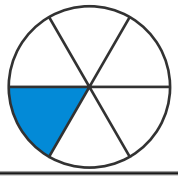	1	6
	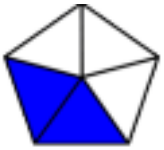	2	5
	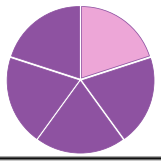	1	5
	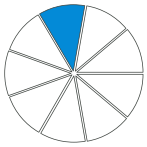	1	9
	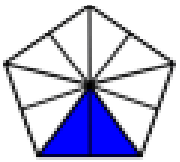	2	10
	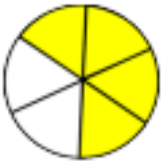	4	6
	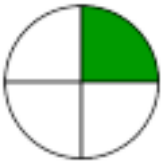	1	4

Grade 2 Fractions Worksheet

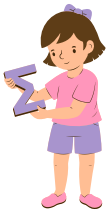

Writing fractions from numerators and denominators

Write the fractions in the first column.

Fraction		Numerator	Denominator
	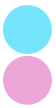	1	2
	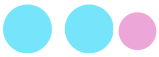	2	3
	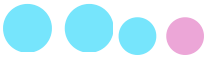	3	4
	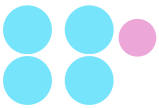	1	5
	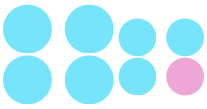	7	8
	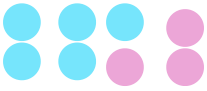	5	9
	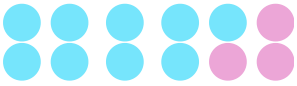	9	12

Grade 2 Fractions Worksheet

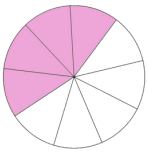

Writing fractions from numerators and denominators

Write the fractions in the first column.

Fraction		Numerator	Denominator
		1	3
		1	8
		2	6
		11	12
		3	9
		5	6
		6	15