Grade 1 Addition Worksheet

Vertical Adding

How many dots are there?

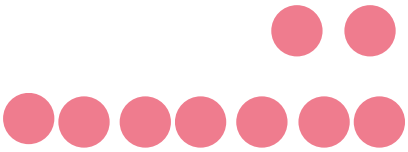

2 + 7

$$\begin{array}{r} 2 \\ +\ 7 \\ \hline \\ \hline \end{array}$$

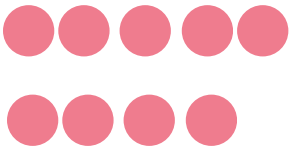

5 + 4

$$\begin{array}{r} 5 \\ +\ 4 \\ \hline \\ \hline \end{array}$$

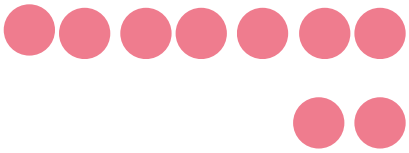

7 + 2

$$\begin{array}{r} 7 \\ +\ 2 \\ \hline \\ \hline \end{array}$$

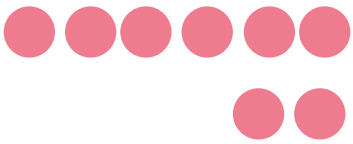

6 + 2

$$\begin{array}{r} 6 \\ +\ 2 \\ \hline \\ \hline \end{array}$$

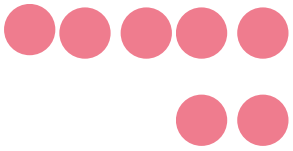

5 + 3

$$\begin{array}{r} 5 \\ +\ 2 \\ \hline \\ \hline \end{array}$$

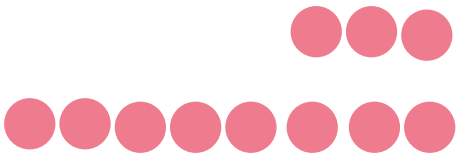

3 + 8

$$\begin{array}{r} 3 \\ +\ 8 \\ \hline \\ \hline \end{array}$$