Grade 2 Counting Money Worksheet

Counting money – the 4 common coins plus $1 bills

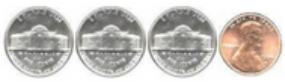

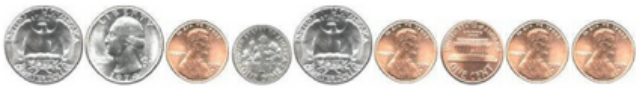

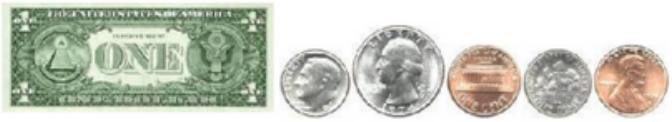

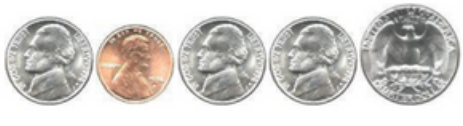

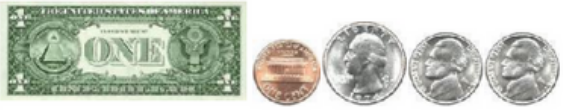

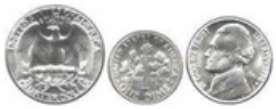

Add the coins

Grade 2 Counting Money Worksheet

Counting money – the 4 common coins plus $1 bills

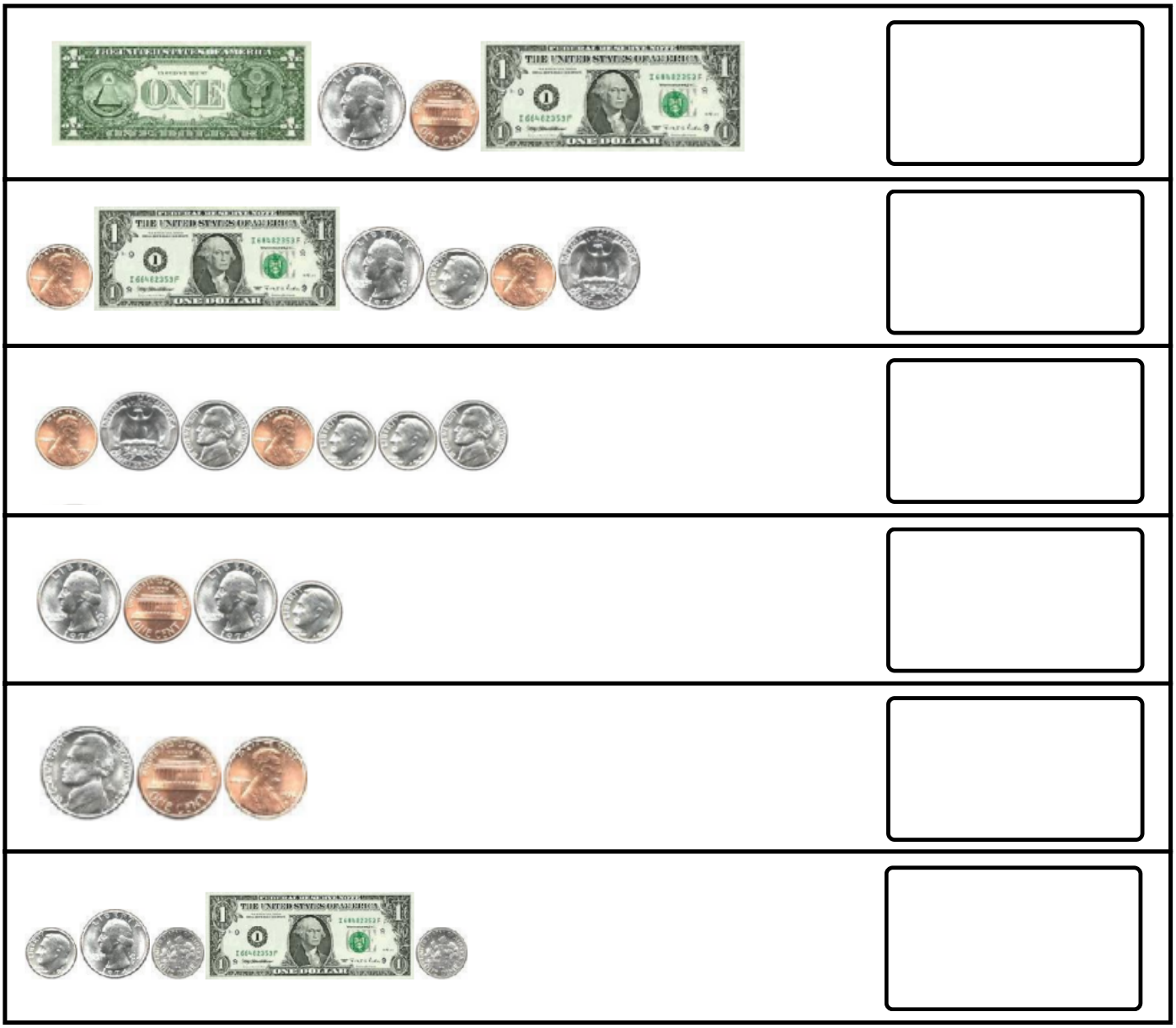

Add the coins

Grade 2 Counting Money Worksheet

Counting money – the 4 common coins plus $1 bills

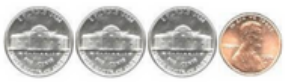

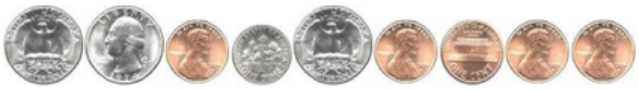

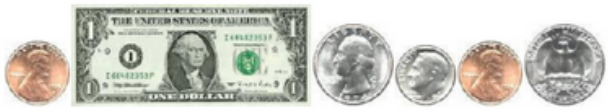

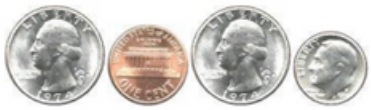

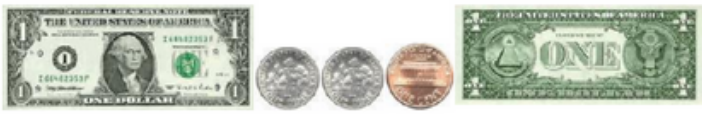

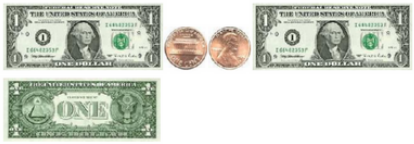

Add the coins

Grade 2 Counting Money Worksheet

Counting money – the 4 common coins plus $1 bills

Add the coins

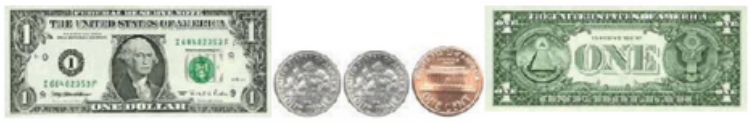

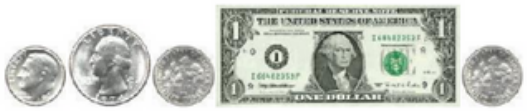

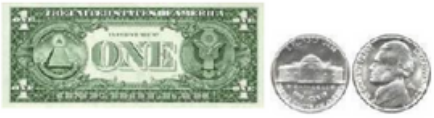

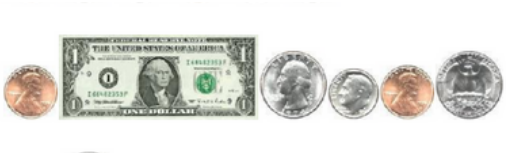

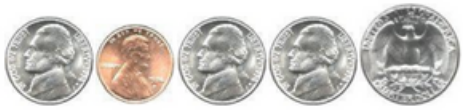

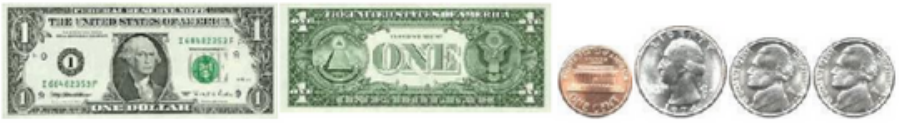