Grade 1 Geometry Worksheet

ROTATING SHAPES

Draw 3 more triangles by rotating the first triangle.

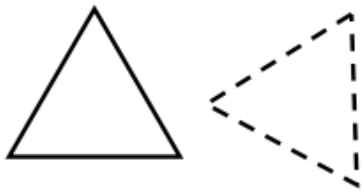

Draw 3 more squares by rotating the first square.

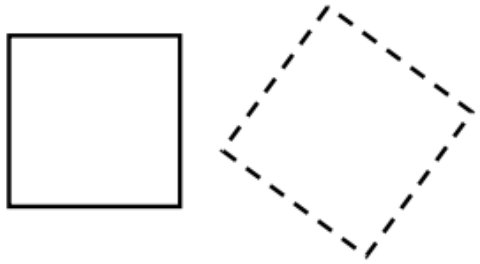

Draw 3 more ovals by rotating the first oval.

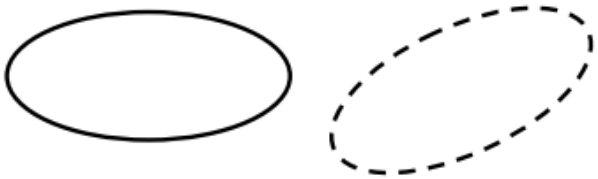

What happens if you rotate a shape all the way around?

_____

_____

Grade 1 Geometry Worksheet

ROTATING SHAPES

Draw 3 more circles by rotating the first circle.

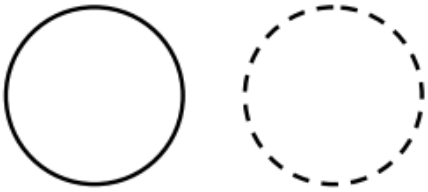

Draw 3 more rectangles by rotating the first rectangle.

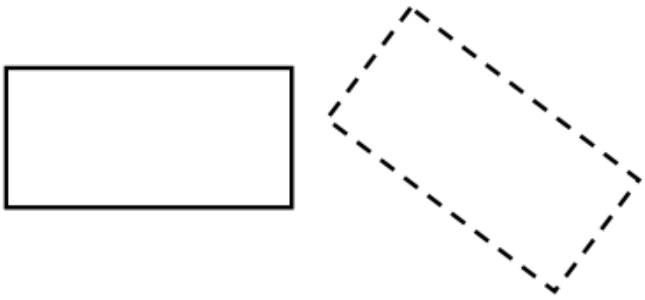

Draw 3 more diamonds by rotating the first diamond.

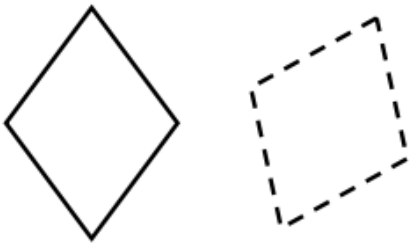

Which shape looks the same after rotating?

_____