Grade 1 Ordering Numbers Worksheet

Ascending order (1-30)

Write the numbers from smallest to biggest.

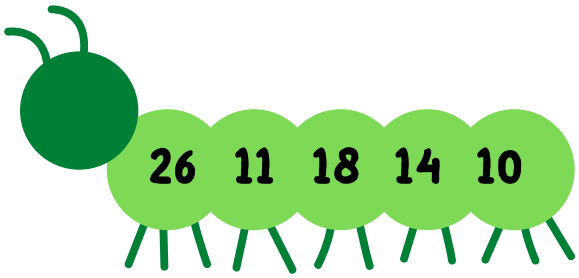

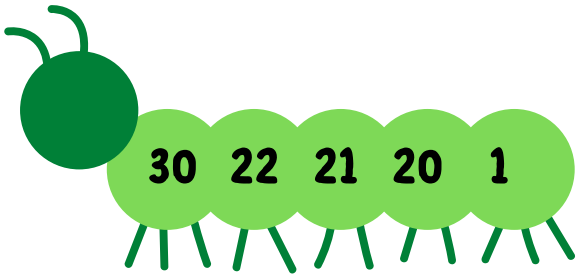

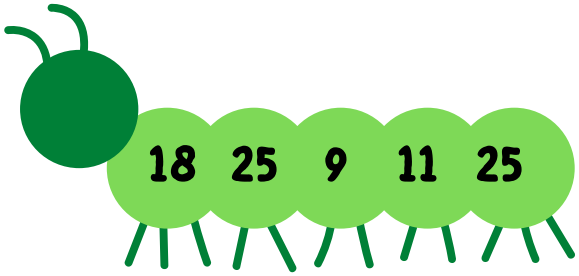

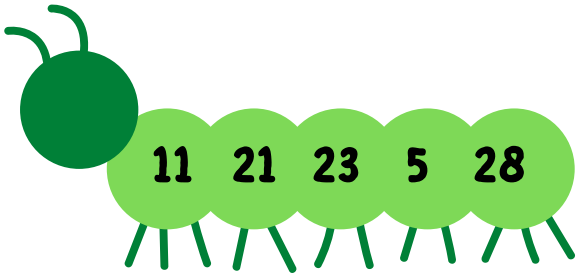

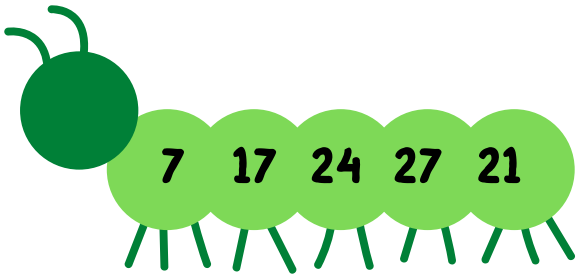

Grade 1 Ordering Numbers Worksheet

Ascending order (1-50)

Write the numbers from smallest to biggest

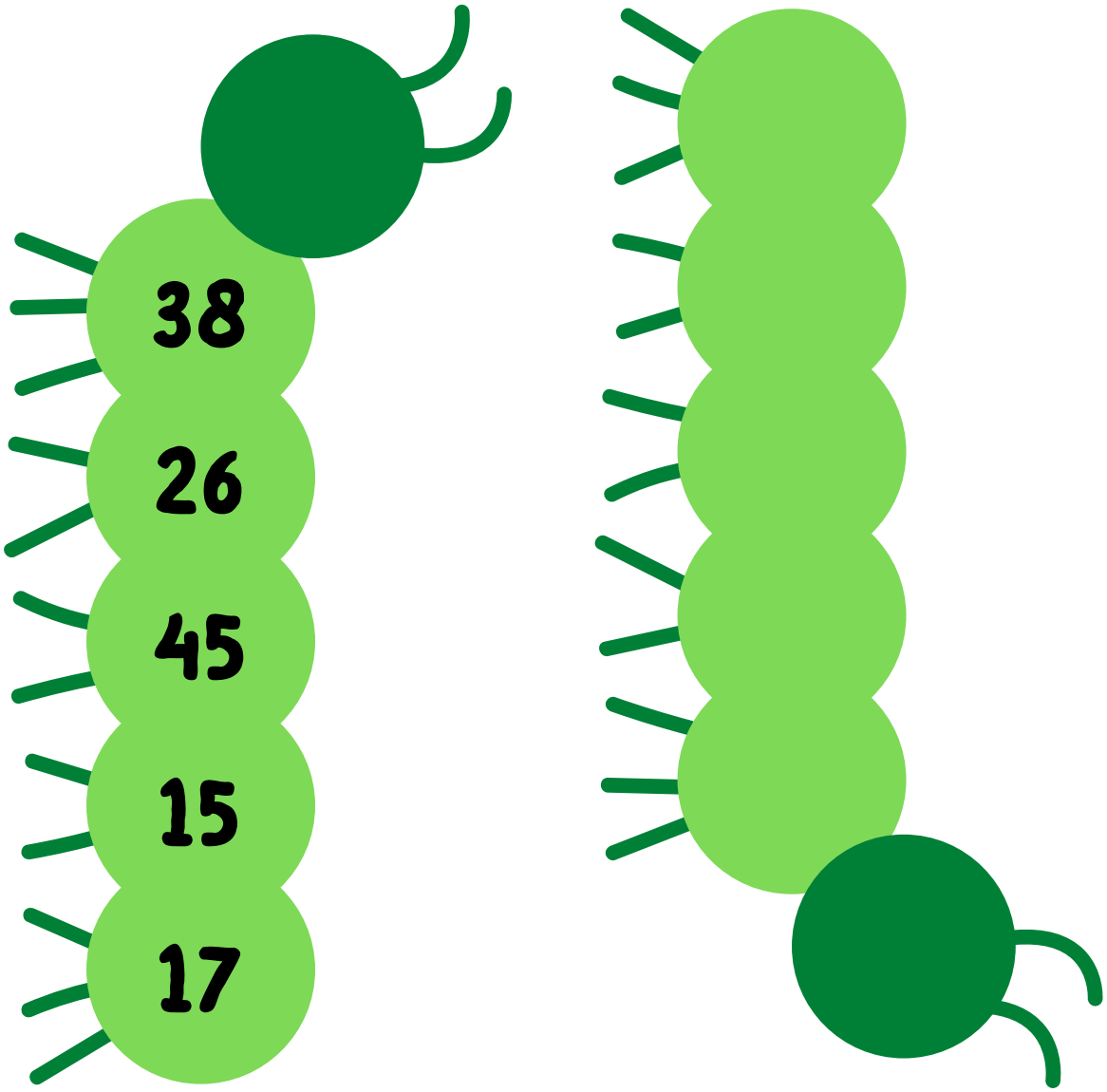

Grade 1 Ordering Numbers Worksheet

Descending order (1-100)

Write the numbers from smallest to biggest

65 76 54 88

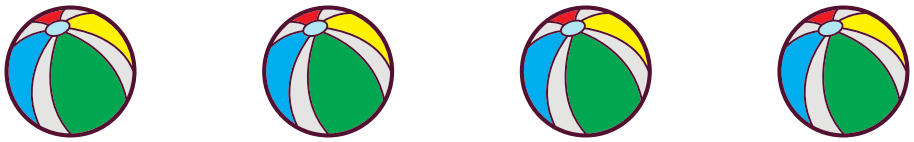

44 98 24 75

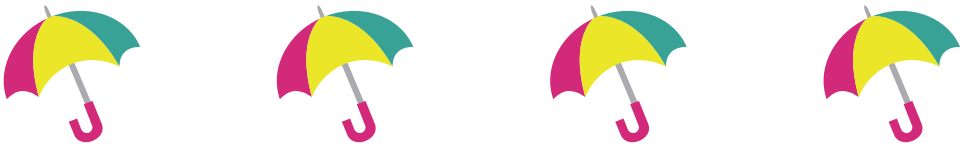

70 38 9 28

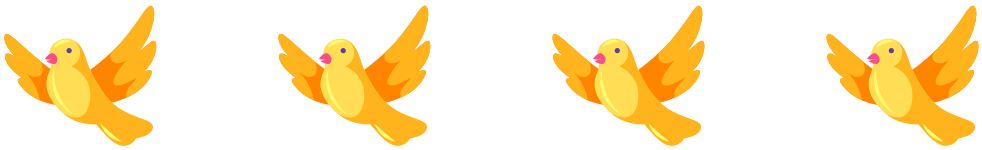