Grade 2 Fractions Worksheet

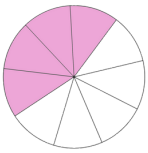

Identify numerators and denominators

Fill in the table.

Fraction		Numerator	Denominator
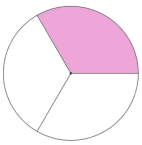	$\frac{1}{3}$		
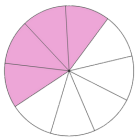	$\frac{4}{9}$		
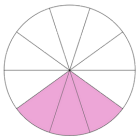	$\frac{...}{...}$		
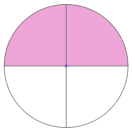	$\frac{...}{...}$		
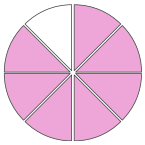	$\frac{...}{...}$		
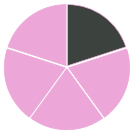	$\frac{...}{...}$		
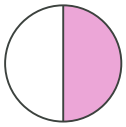	$\frac{...}{...}$		

Grade 2 Fractions Worksheet

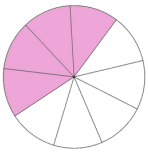

Identify numerators and denominators

Fill in the table.

Fraction		Numerator	Denominator
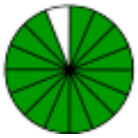			
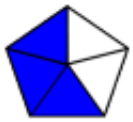			
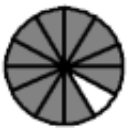			
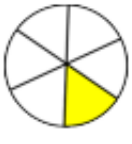			
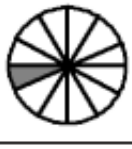			
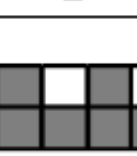			
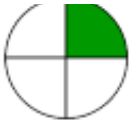			

Grade 2 Fractions Worksheet

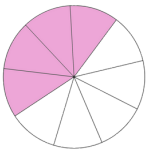

Identify numerators and denominators

Fill in the table.

Fraction		Numerator	Denominator
$\frac{1}{3}$			
$\frac{1}{6}$			
$\frac{1}{12}$			
$\frac{3}{5}$			
$\frac{6}{8}$			
$\frac{11}{12}$			
$\frac{15}{6}$			