Grade 2 Time Worksheet

Elapsed time - forwards and backwards (whole hours)

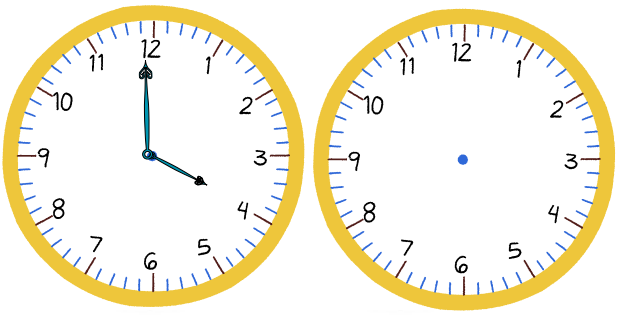

Draw the clock hands to show the time it was or will be.

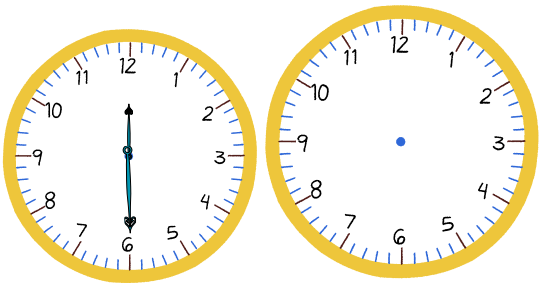

What time will it be in 5 hours?

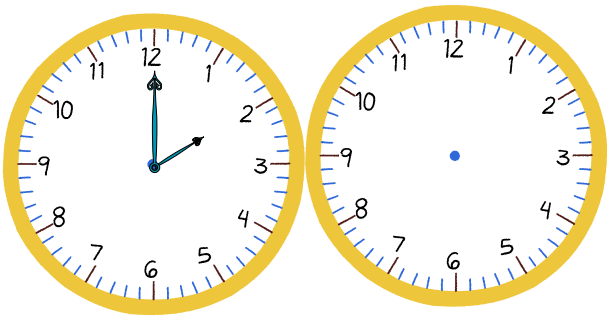

What time will it be in 2 hours?

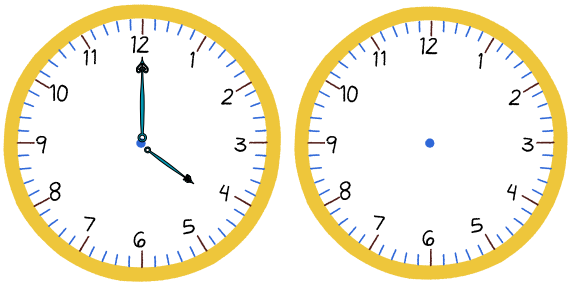

What time will it be in 1 hour?

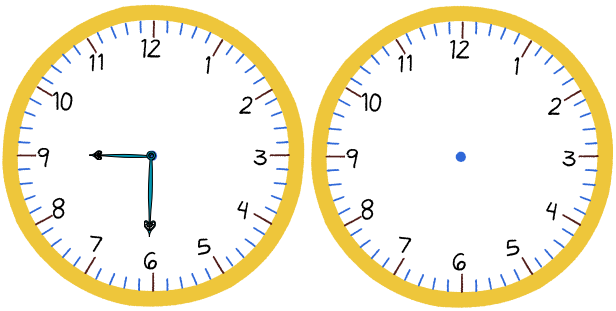

What time will it be in 2 hours?

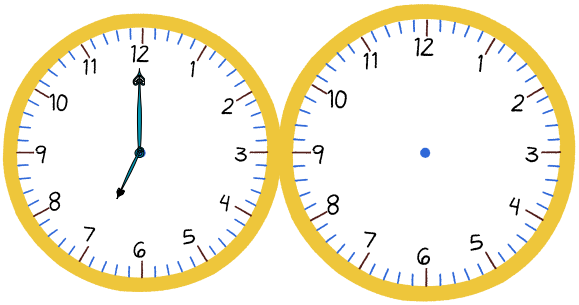

What time will it be in 3 hours?

What time will it be in 4 hours?

Grade 2 Time Worksheet

Elapsed time - forwards and backwards (whole hours)

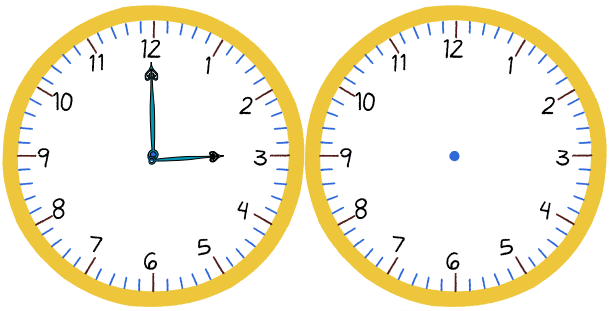

Draw the clock hands to show the time it was or will be.

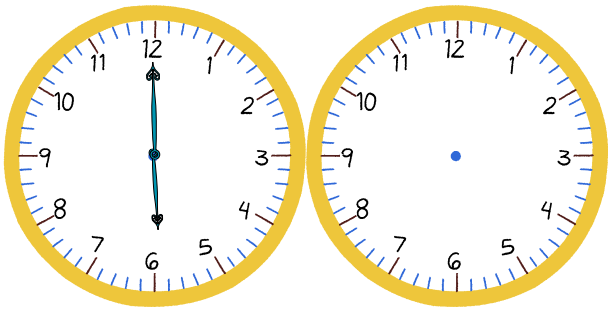

What time will it be in 5 hours?

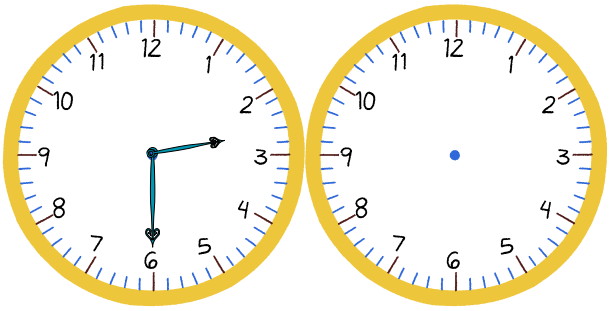

What time will it be in 5 hours?

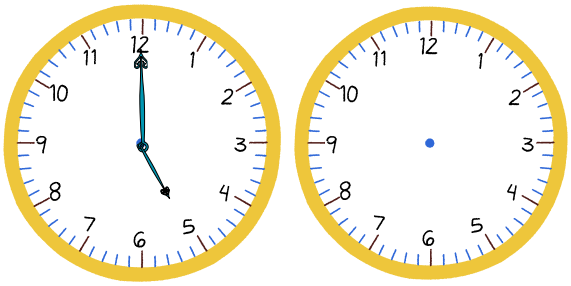

What time will it be in 5 hours?

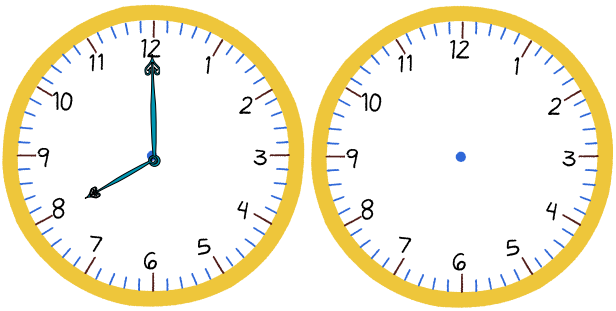

What time will it be in 5 hours?

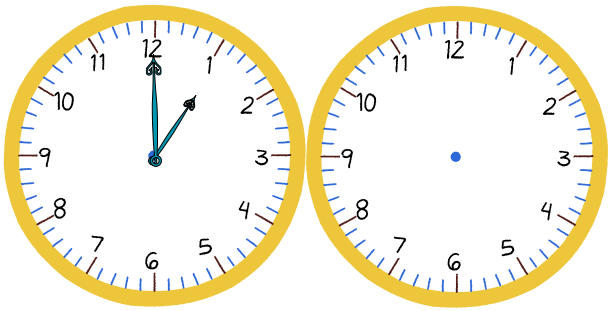

What time will it be in 5 hours?

What time will it be in 5 hours?