Grade 2 Time Worksheet

Elapsed time - half hours

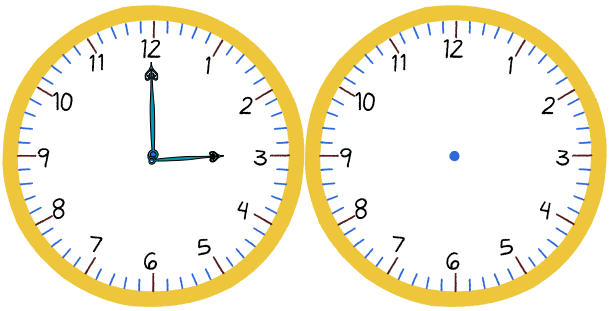

Draw the clock hands to show the time it was or will be.

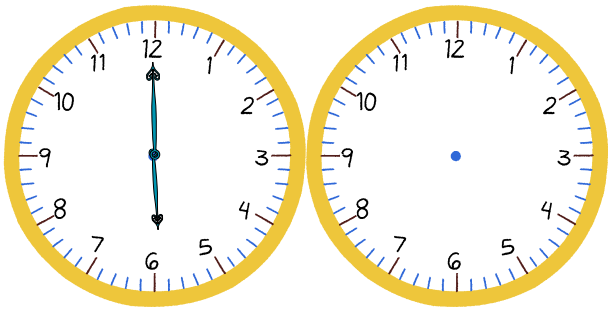

What time will it be in 5 hours 30 minutes?

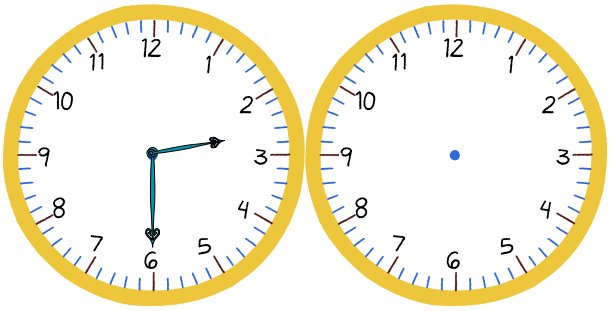

What time will it be in 2 hours?

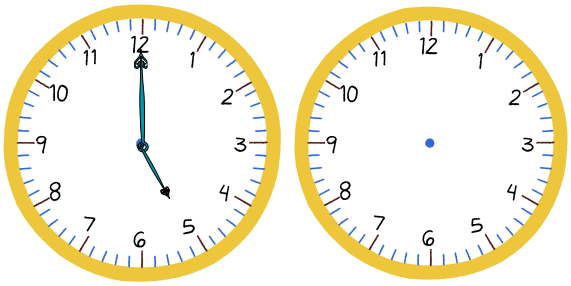

What time will it be in 1 hour 30 minutes?

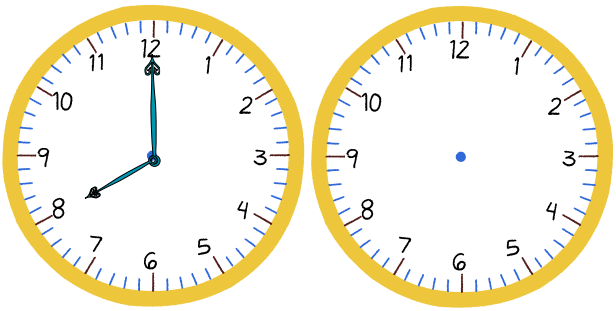

What time will it be in 1 hour 30 minutes?

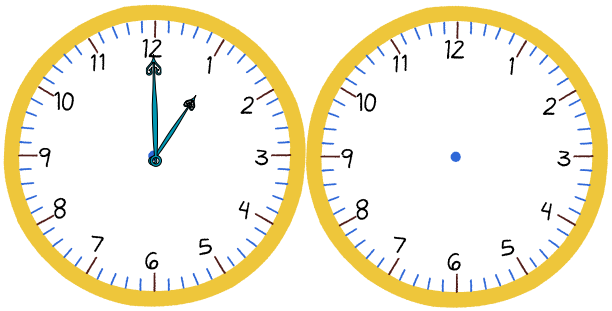

What time will it be in 4 hours 30 minutes?

What time will it be in 1 hour 30 minutes?

Grade 2 Time Worksheet

Elapsed time - half hours

Draw the clock hands to show the time it was or will be.

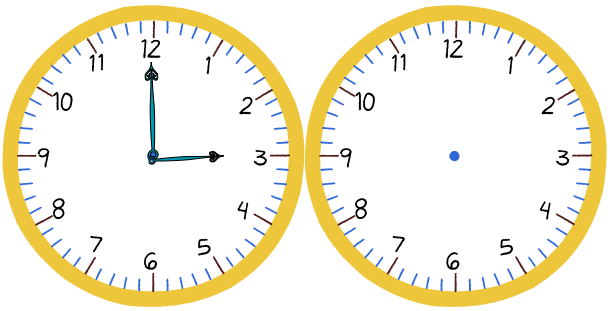

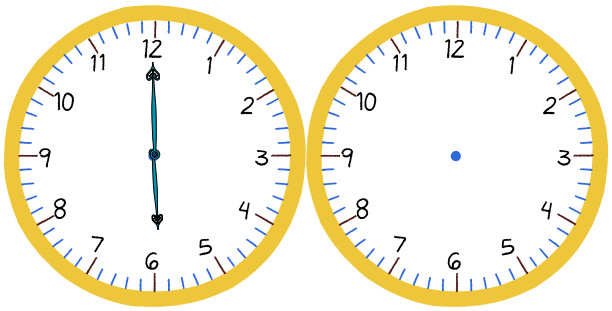

What time will it be in 1 hour 30 minutes?

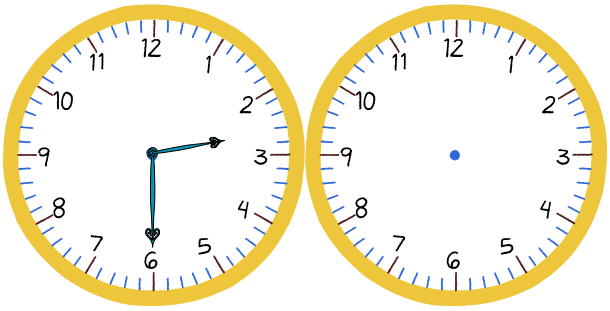

What time will it be in 4 hours?

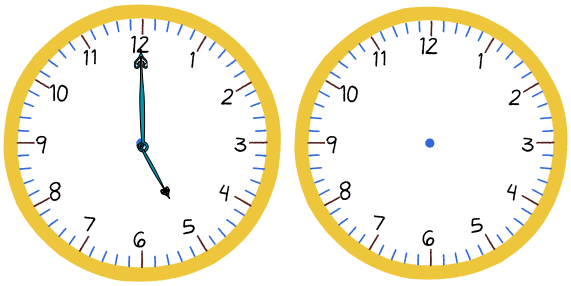

What time will it be in 5 hours 30 minutes?

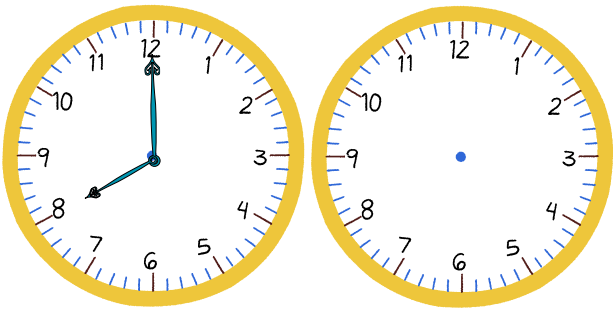

What time will it be in 1 hour 30 minutes?

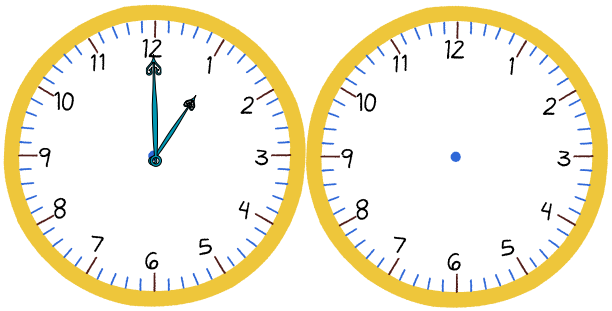

What time will it be in 1 hour 30 minutes?

What time will it be in 5 hours 30 minutes?

Grade 2 Time Worksheet

Elapsed time - half hours

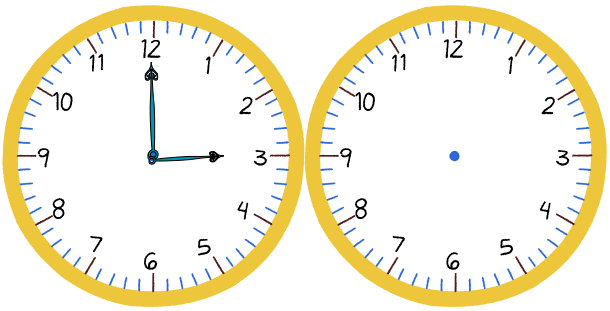

Draw the clock hands to show the time it was or will be.

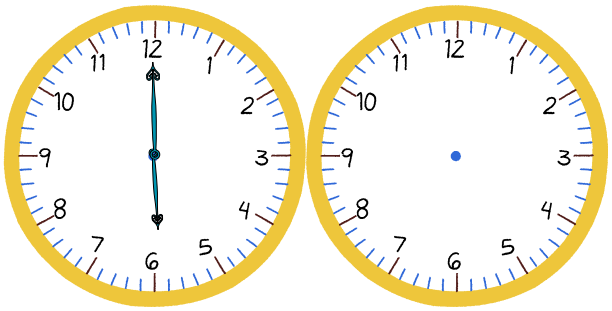

What time will it be in 4 hours 30 minutes?

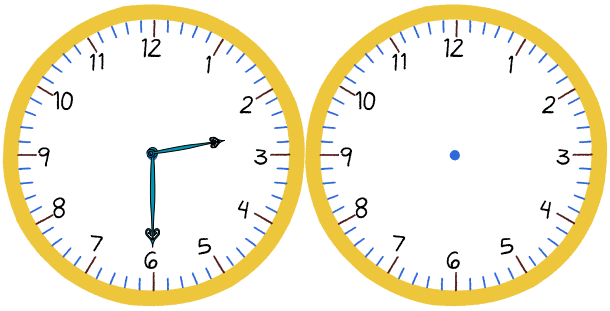

What time will it be in 5 hours?

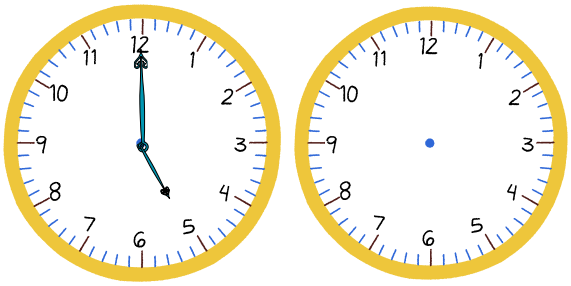

What time will it be in 2 hours 30 minutes?

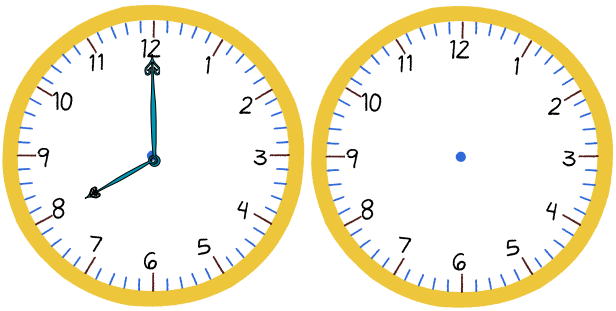

What time will it be in 2 hours?

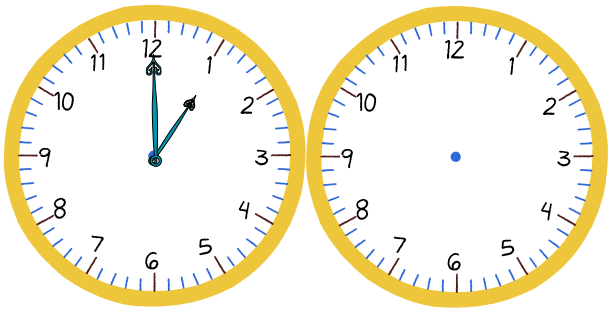

What time will it be in 2 hours?

What time will it be in 4 hours?

Grade 2 Time Worksheet

Elapsed time - half hours

Draw the clock hands to show the time it was or will be.

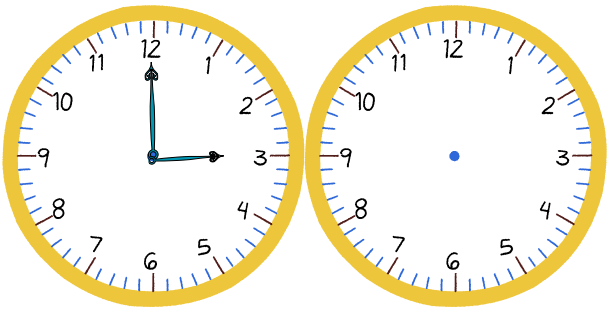

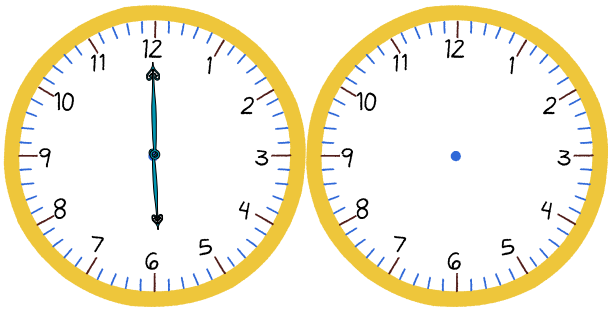

What time will it be in 3 hours 30 minutes?

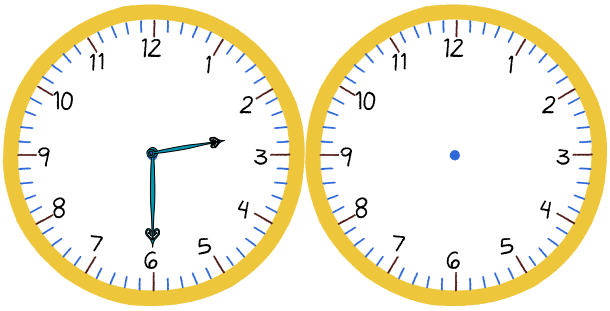

What time will it be in 5 hours?

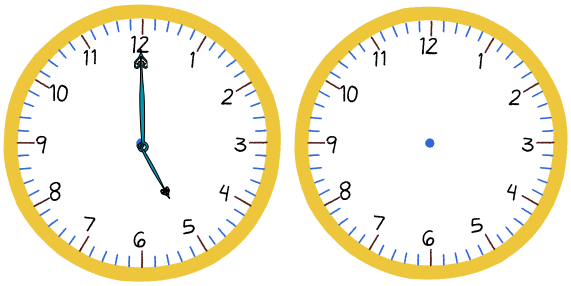

What time will it be in 2 hours?

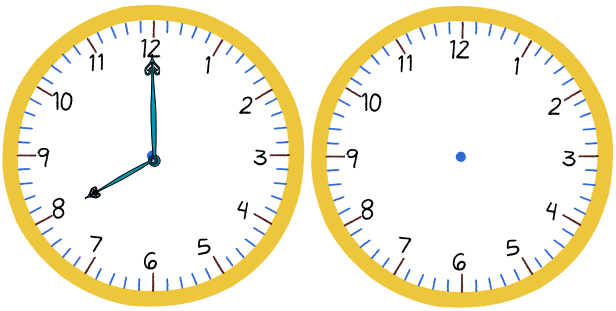

What time will it be in 5 hours 30 minutes?

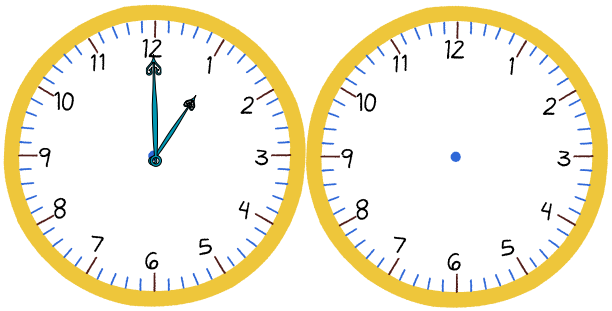

What time will it be in 1 hour?

What time will it be in 2 hours 30 minutes?