Grade 2 Geometry Worksheet

Counting Edges and Vertices

Fill in the following table.

Shape	Name	Naumber of Sides	Number Of Vertices
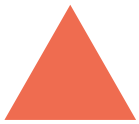	Triangle		
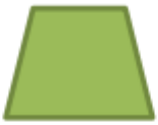	Rectangle		
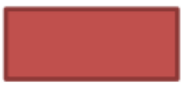	Rectangle		
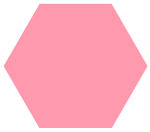	Hexagon		
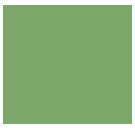	Pentagon		
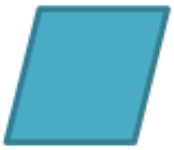	Parallelogram		
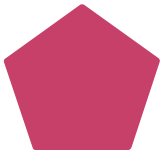	Pentagon		

Grade 2 Geometry Worksheet

Counting Edges and Vertices

color the shapes accordingly

Color the shape with **fewer vertices**.

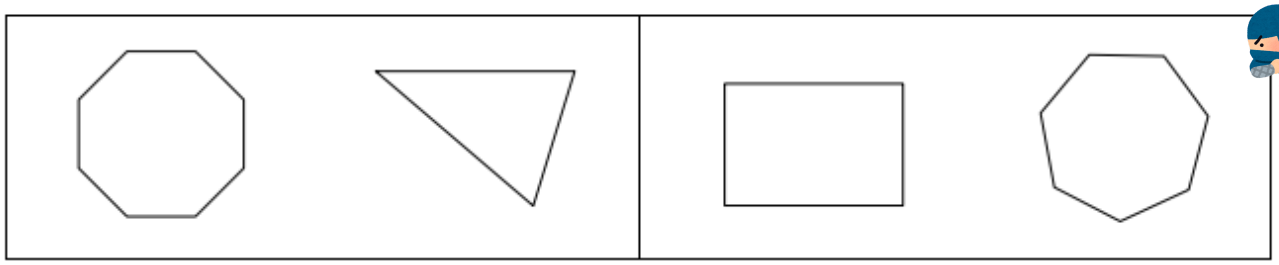

Color the shape with **fewer edges or sides**.

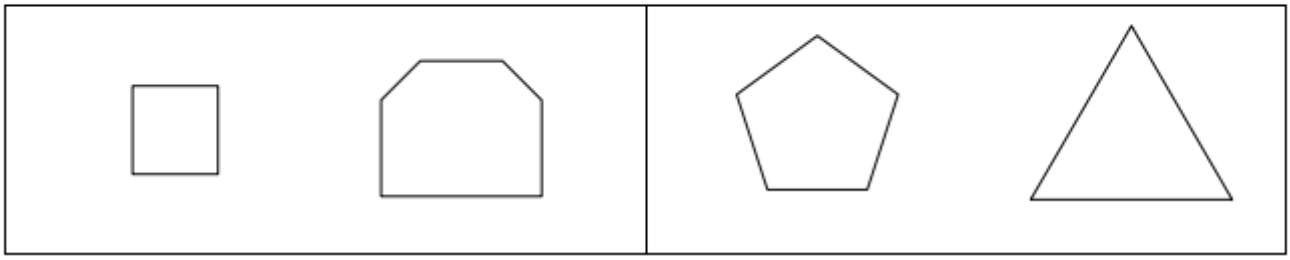

Color the shape with **more vertices**.

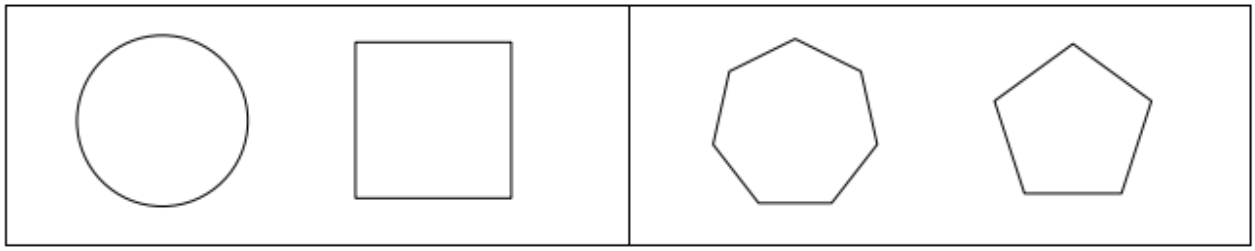

Color the shape with **more edges or sides**.

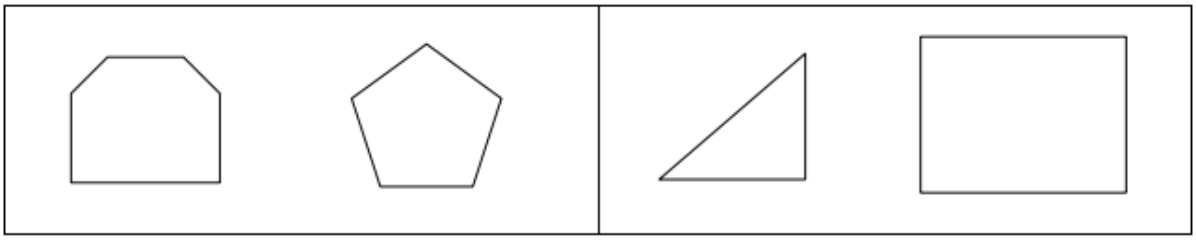