Grade 2 Time Worksheet

Telling time - quarter hours (draw the clock)

Draw the time shown on each clock.

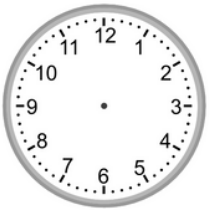	6:45
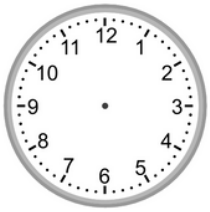	5:00
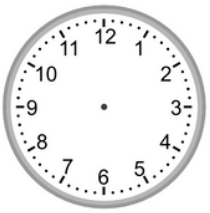	4:30
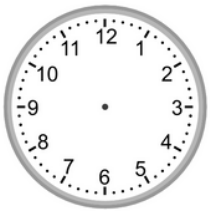	4:00
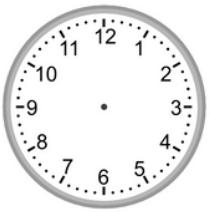	9:15
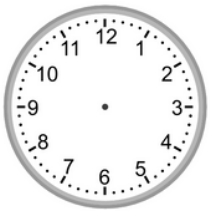	6:15
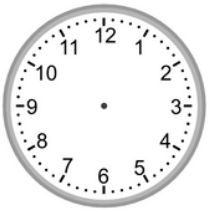	12:45
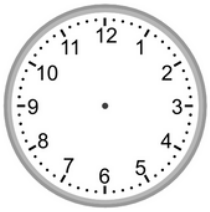	10:00
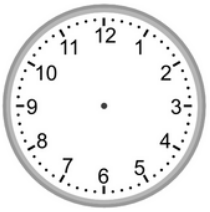	11:45
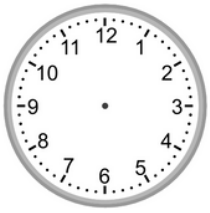	11:45

Grade 2 Time Worksheet

Telling time - quarter hours (draw the clock)

Draw the time shown on each clock.

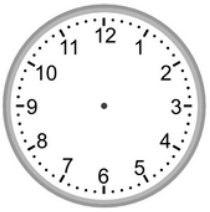	11:15
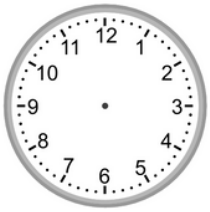	12:00
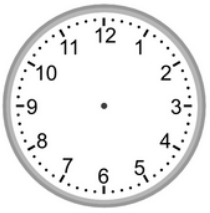	5:30
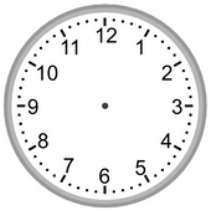	5:45
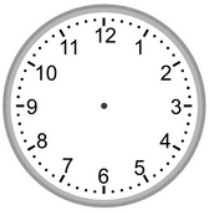	6:45
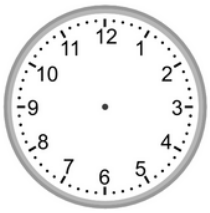	11:45
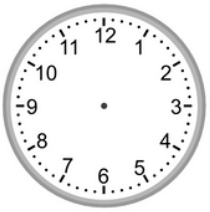	7:15
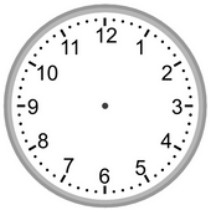	5:30
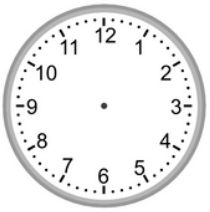	2:30
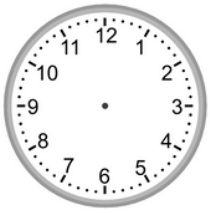	1:45

Grade 2 Time Worksheet

Telling time - quarter hours (draw the clock)

Draw the time shown on each clock.

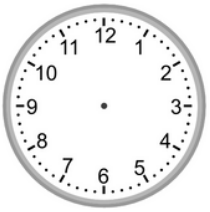	1:30
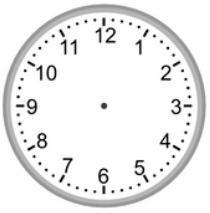	2:30
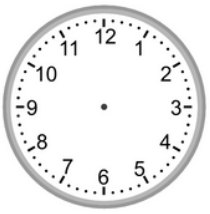	7:45
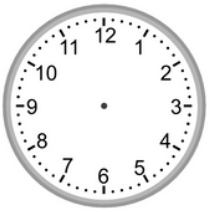	6:45
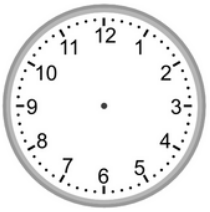	12:45

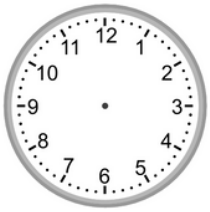	4:00
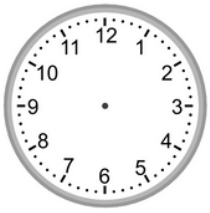	4:15
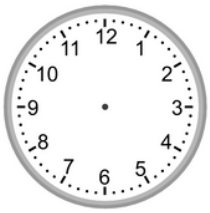	9:15
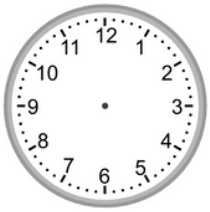	11:30
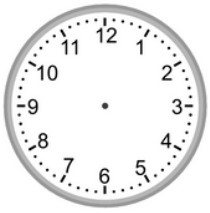	12:45

Grade 2 Time Worksheet

Telling time - quarter hours (draw the clock)

Draw the time shown on each clock.

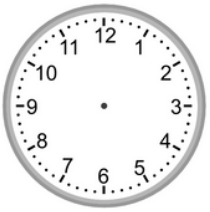	10:45
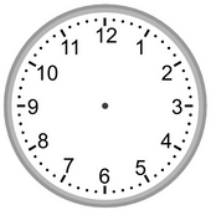	9:30
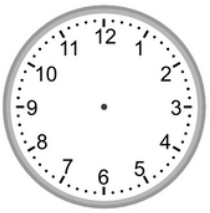	10:30
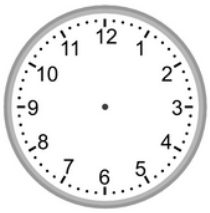	6:30
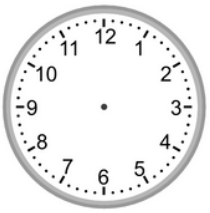	4:45
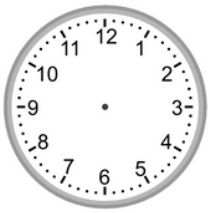	11:00
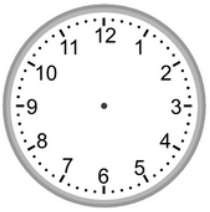	12:15
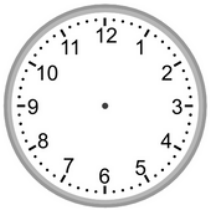	4:45
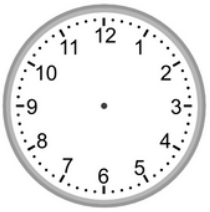	11:45
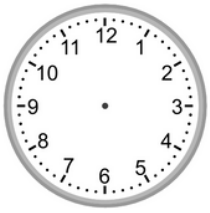	6:45

Grade 2 Time Worksheet

Telling time - quarter hours (draw the clock)

Draw the time shown on each clock.

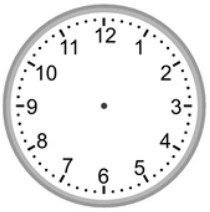	8:00
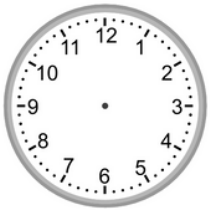	9:30
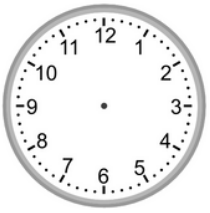	1:45
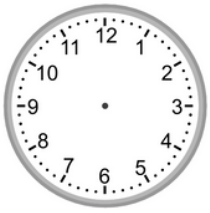	10:45
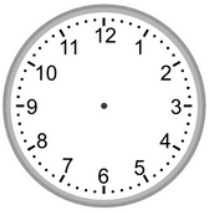	8:45
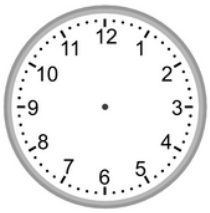	11:00
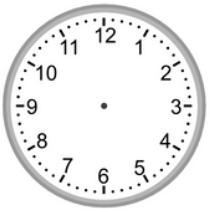	12:15
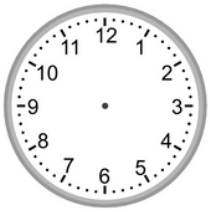	5:45
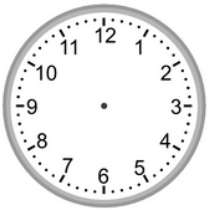	2:30
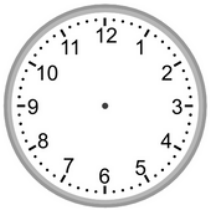	6:45