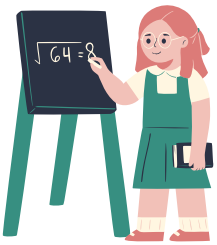

Grade 1 Time Worksheet

TELLING TIME - WHOLE HOURS (DRAW THE CLOCK)

Draw the time shown on each clock

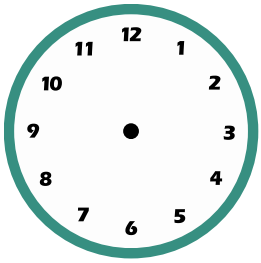

Mario gets up at 06:00

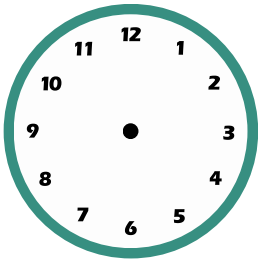

Rudi brushes his teeth at 06:15

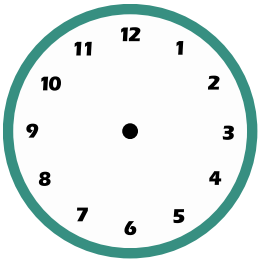

Lisa take a bath at 06:45

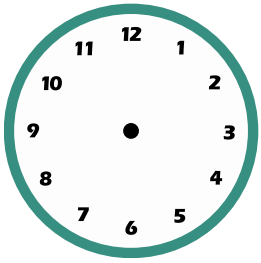

Brian eats breakfast at 07:00

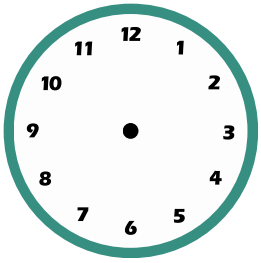

Dina drink a milk at 07:10

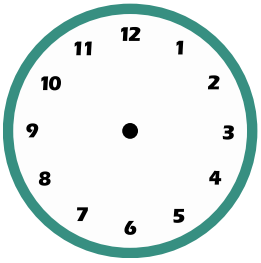

Victoria eats the cereal at 07:15

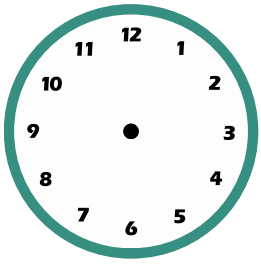

Sinta gets the bus 07:30

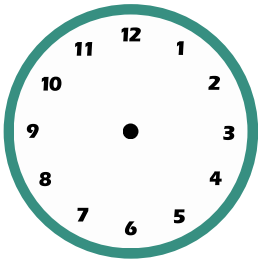

Budi go to halte at 07:15

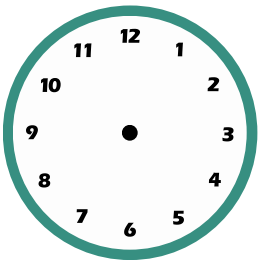

Lala go to school at 08:00

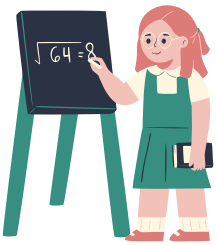

Grade 1 Time Worksheet

TELLING TIME - WHOLE HOURS (DRAW THE CLOCK)

Draw the time shown on each clock

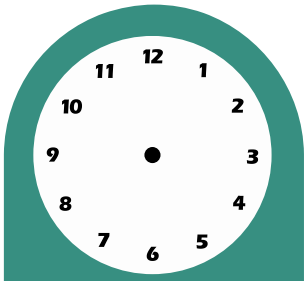

7 : 35

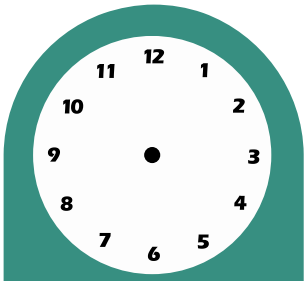

8 : 00

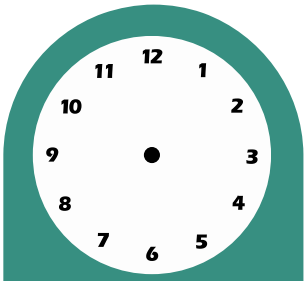

8 : 15

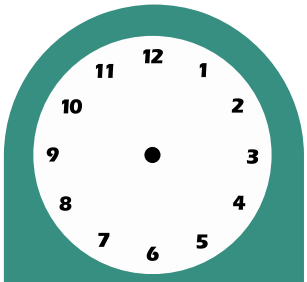

9 : 45

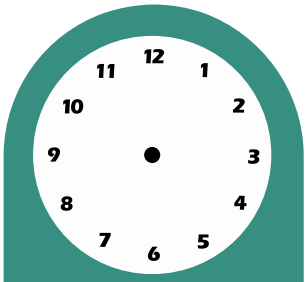

10 : 00

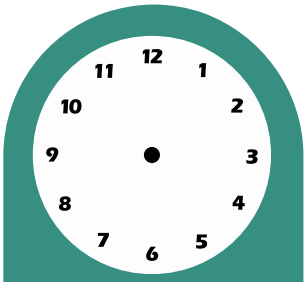

11 : 25

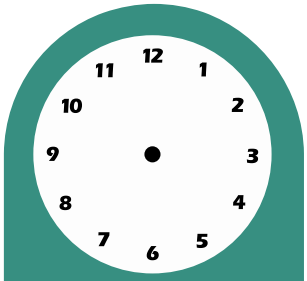

12 : 05

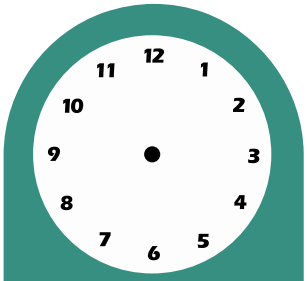

13 : 35

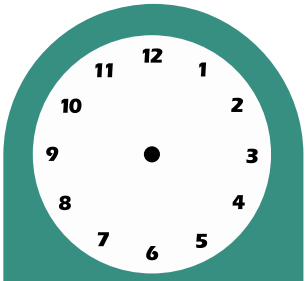

15 : 50

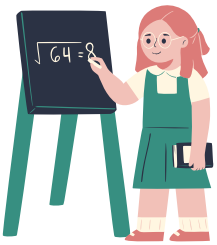

Grade 1 Time Worksheet

TELLING TIME - WHOLE HOURS (DRAW THE CLOCK)

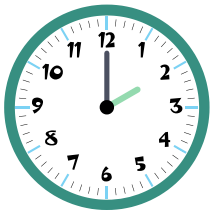

circle the correct timiing

12:

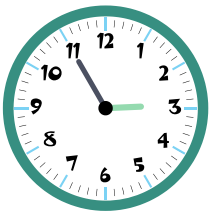

00 2:00

2:

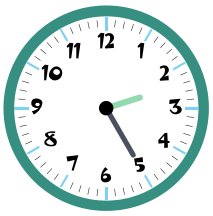

55 3:55

2:

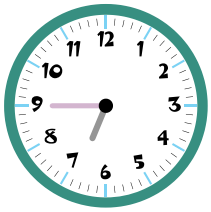

05 2:25

6:

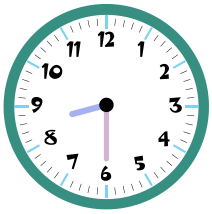

45 7:09

9:

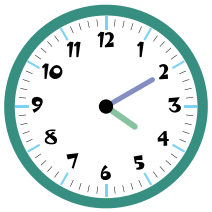

30 8:30

4:02 4:10

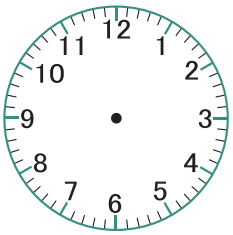

Draw the hands of the clock to show the given time.

6:00

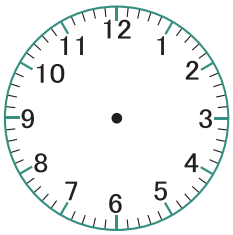

8:30

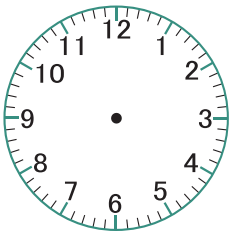

10:15

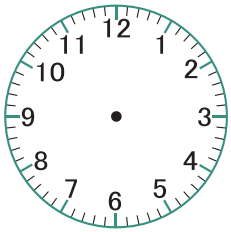

12:45

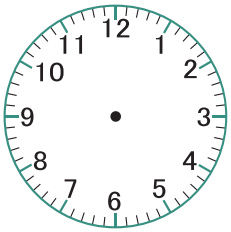

2:55

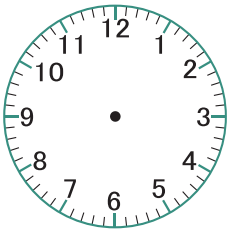

5:20