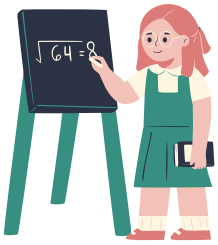

Grade 1 Time Worksheet

TELLING TIME - QUARTER HOURS (DRAW THE CLOCK)

Draw the time shown on each clock.

1.

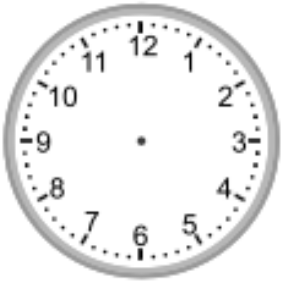

9:30

2.

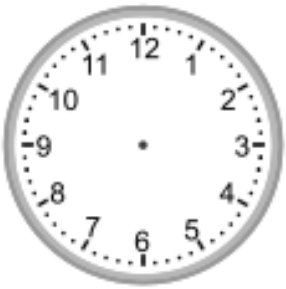

2:45

3.

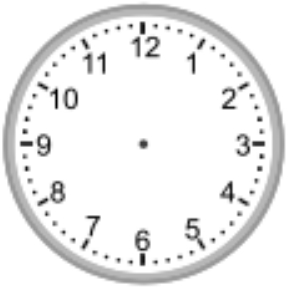

11:30

4.

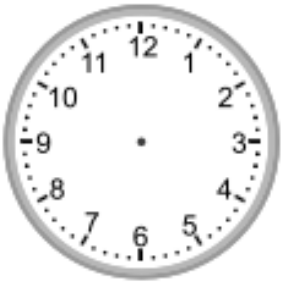

10:45

5.

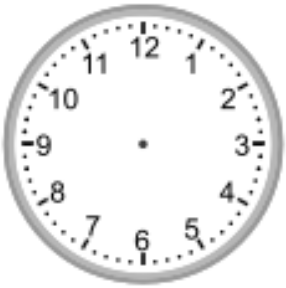

7:30

6.

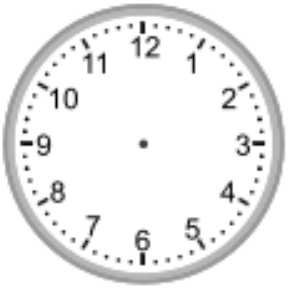

5:00

7.

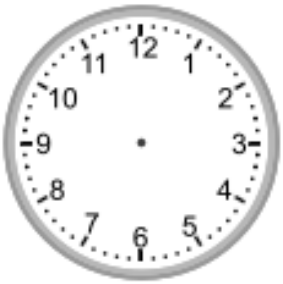

7:15

8.

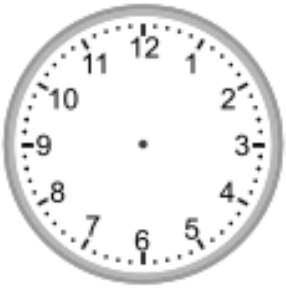

10:00

9.

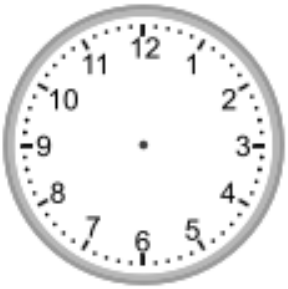

1:30

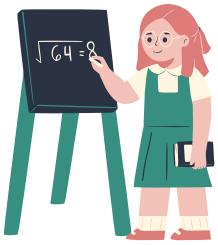

Grade 1 Time Worksheet

TELLING TIME - QUARTER HOURS (DRAW THE CLOCK)

Draw the time shown on each clock.

1.

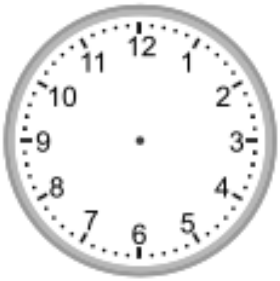

12:15

2.

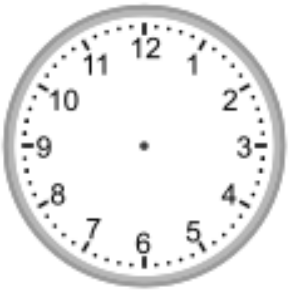

9:00

3.

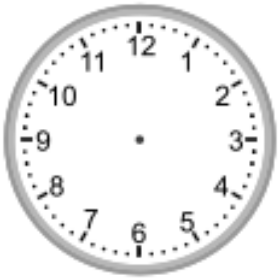

2:00

4.

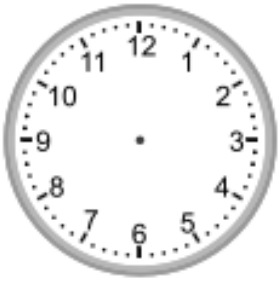

5:15

5.

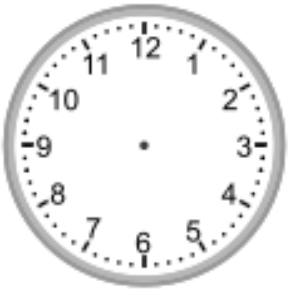

11:45

6.

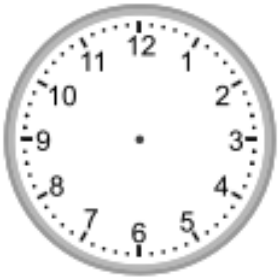

7:45

7.

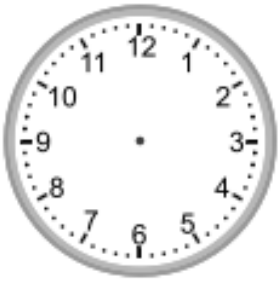

6:00

8.

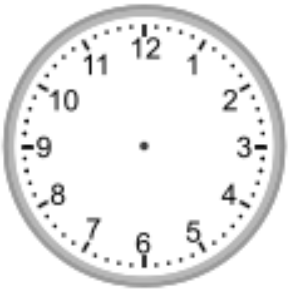

6:15

9.

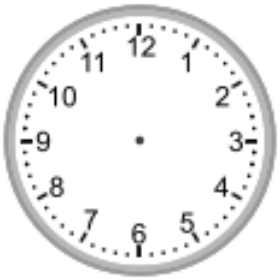

4:15

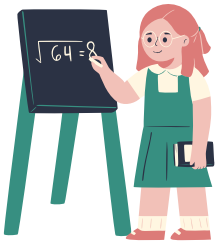

Grade 1 Time Worksheet

TELLING TIME - QUARTER HOURS (DRAW THE CLOCK)

Draw the time shown on each clock.

1.

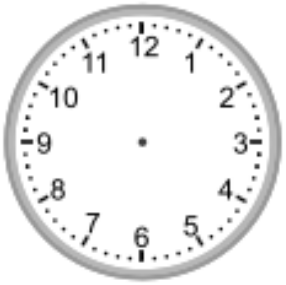

9:30

2.

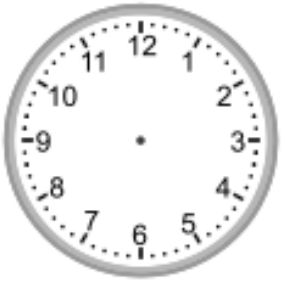

9:00

3.

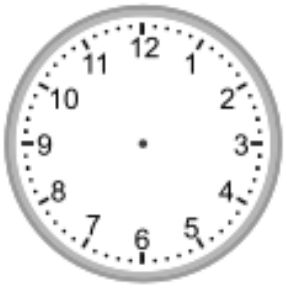

5:30

4.

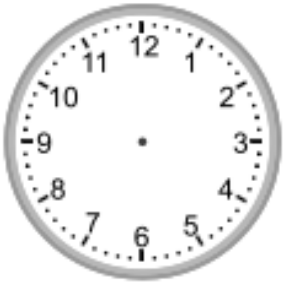

10:45

5.

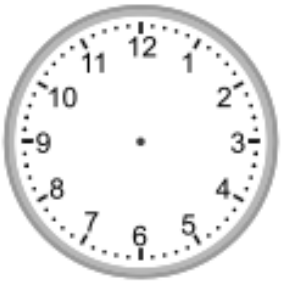

11:45

6.

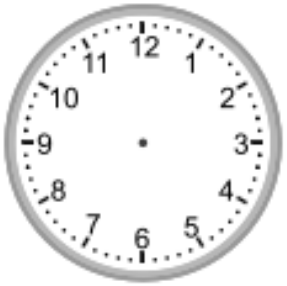

11:15

7.

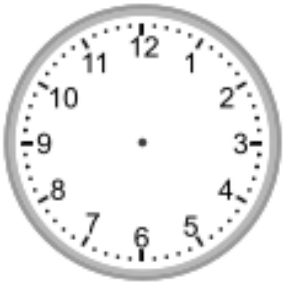

7:15

8.

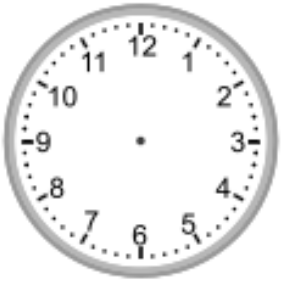

6:15

9.

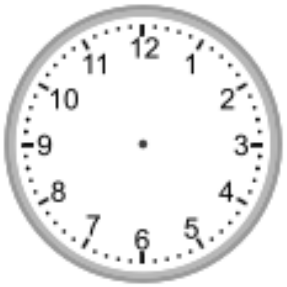

3:00