Grade 1 Fractions Workshee

DIVIDING SHAPES INTO TWO EQUAL PARTS

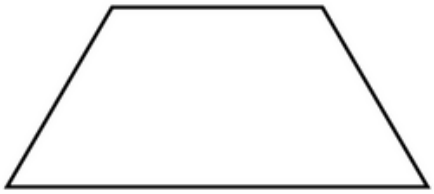

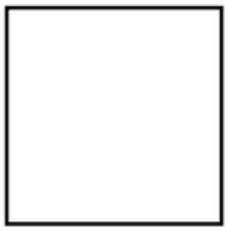

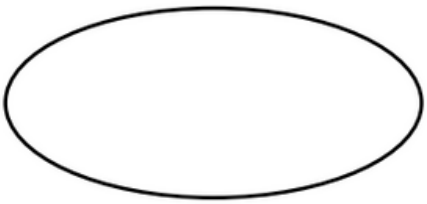

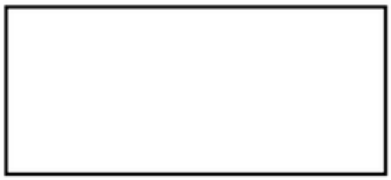

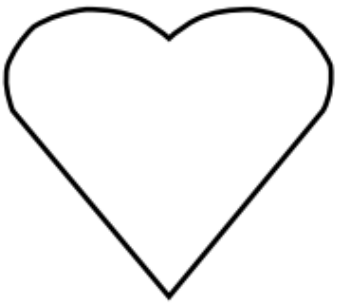

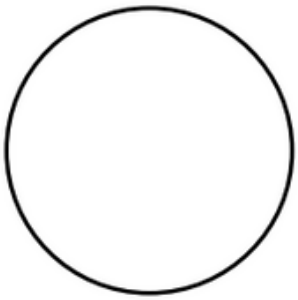

Instructions Draw lines to divide these shapes into 2 equal parts.

Grade 1 Fractions Workshee

DIVIDING SHAPES INTO FOUR EQUAL PARTS

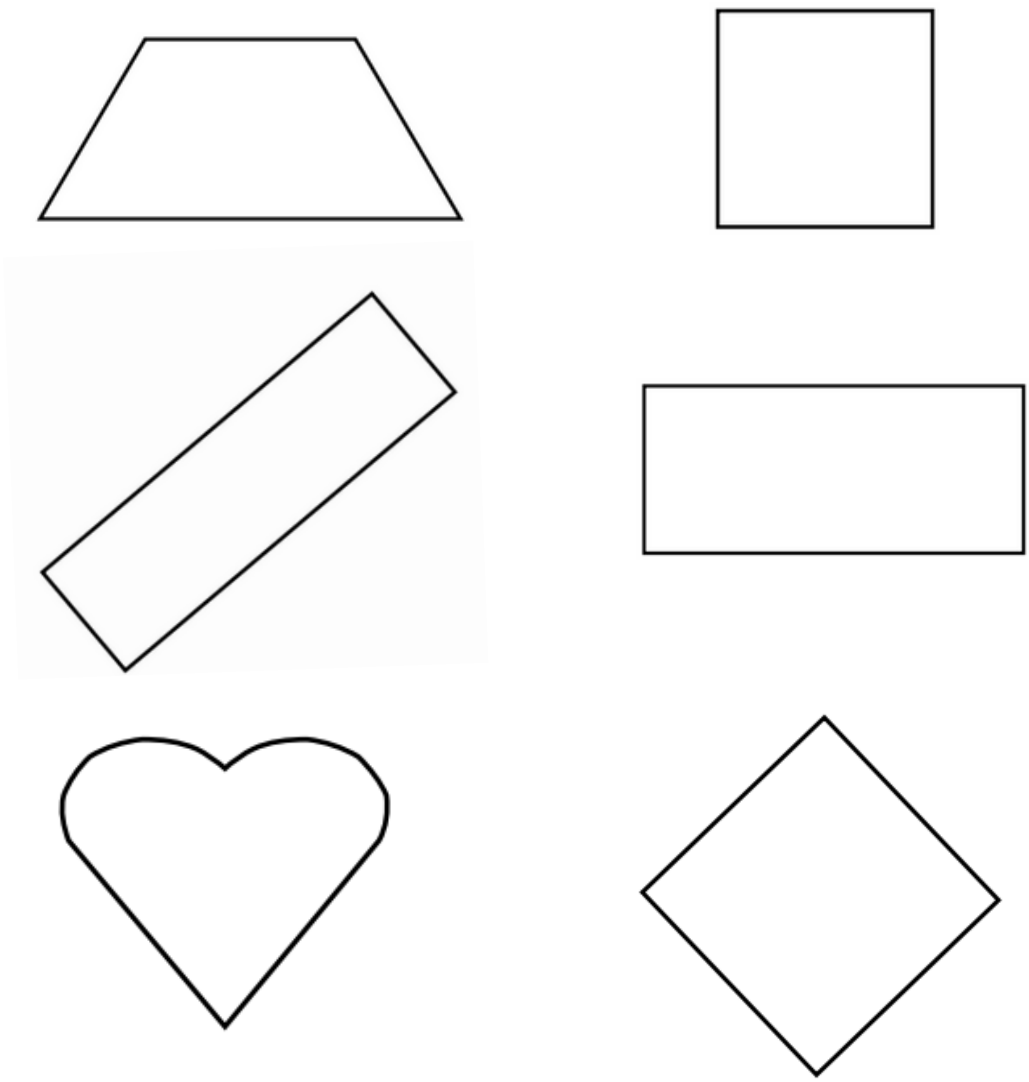

Draw lines to divide these shapes into 4 equal parts.

Grade 1 Fractions Workshee

DIVIDING SHAPES INTO EQUAL PARTS

Divide each shape into the number of equal parts shown. Remember, all parts must be identical.

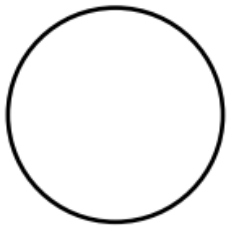

quarters (4 parts)

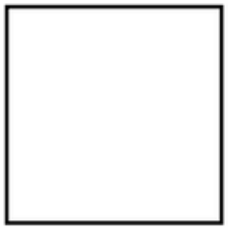

halves (2 parts)

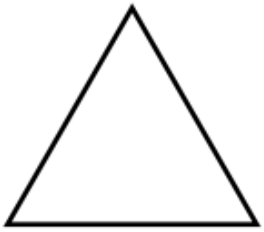

halves (2 parts)

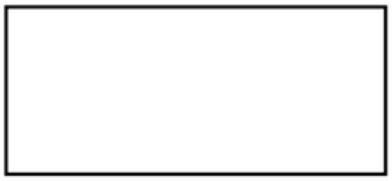

quarters (4 parts)

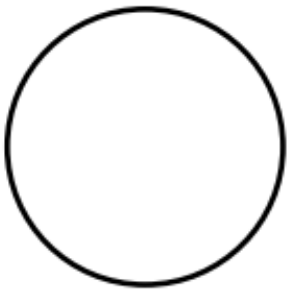

halves (2 parts)

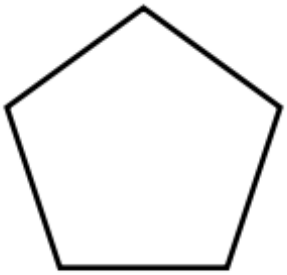

fifths (5 parts)

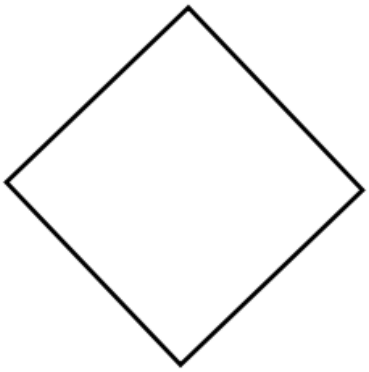

halves (2 parts)

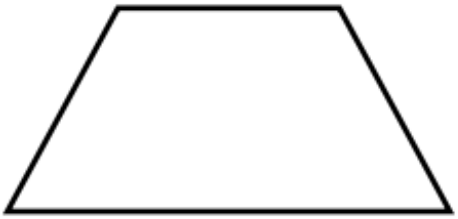

halves (2 parts)