Grade 1 Counting Worksheet

Counting and combining (1-10)

Count the birds. Fill in the blanks. How many birds in all?

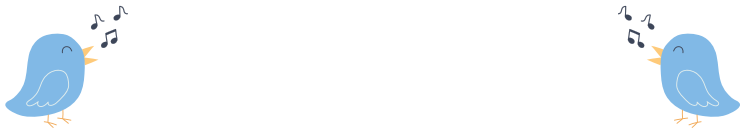

1 BIRDS AND 1 MORE BIRD ON THE WIRE.

2

_____ BIRDS AND _____ MORE BIRD ON THE WIRE.

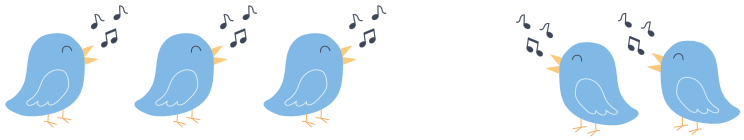

_____ BIRDS AND _____ MORE BIRD ON THE WIRE.

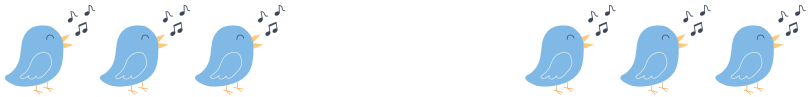

_____ BIRDS AND _____ MORE BIRD ON THE WIRE.

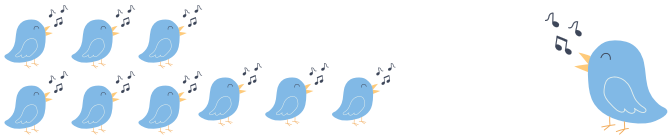

_____ BIRDS AND _____ MORE BIRD ON THE WIRE.

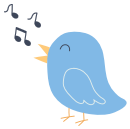

Grade 1 Counting Worksheet

Counting and combining (1-20)

Count the birds. Fill in the blanks. How many birds in all?

_____ BIRDS AND_____MORE BIRD ON THE WIRE.

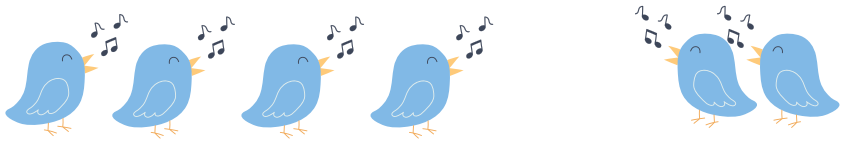

_____ BIRDS AND_____MORE BIRD ON THE WIRE.

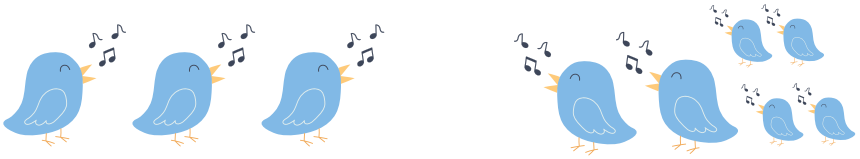

_____ BIRDS AND_____MORE BIRD ON THE WIRE.

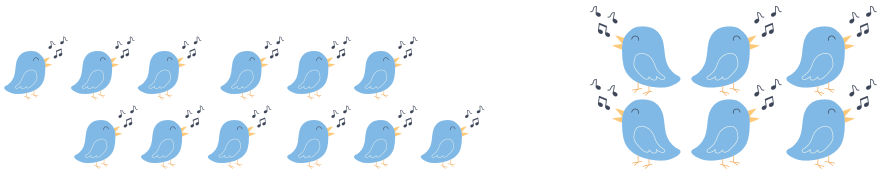

_____ BIRDS AND_____MORE BIRD ON THE WIRE.

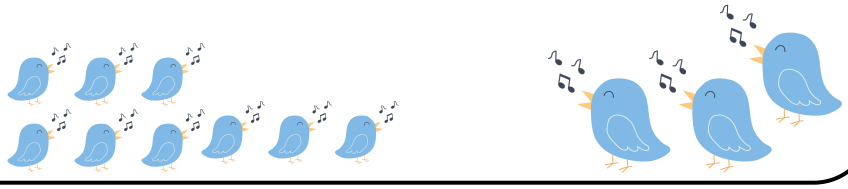

_____ BIRDS AND_____MORE BIRD ON THE WIRE.

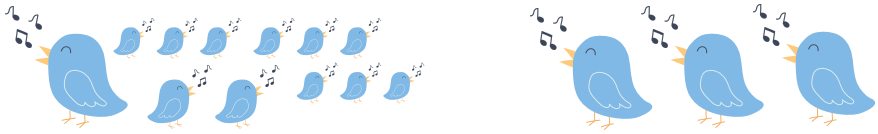

Grade 1 Counting Worksheet

Count and compare

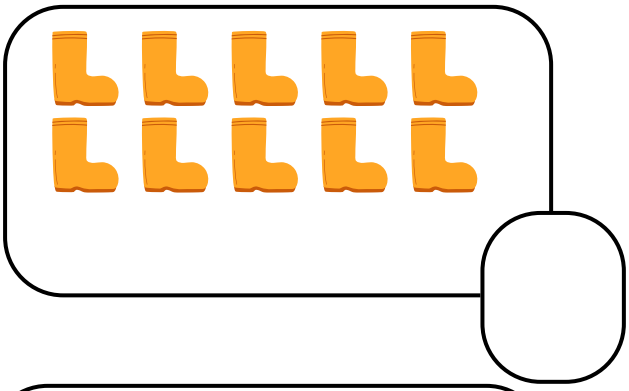

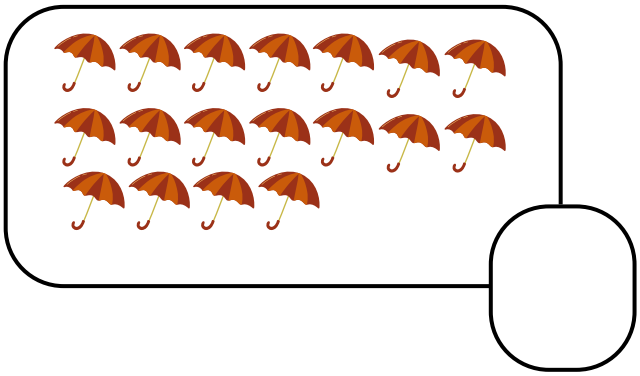

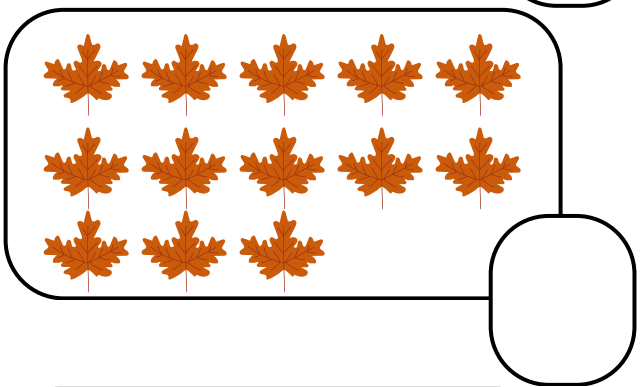

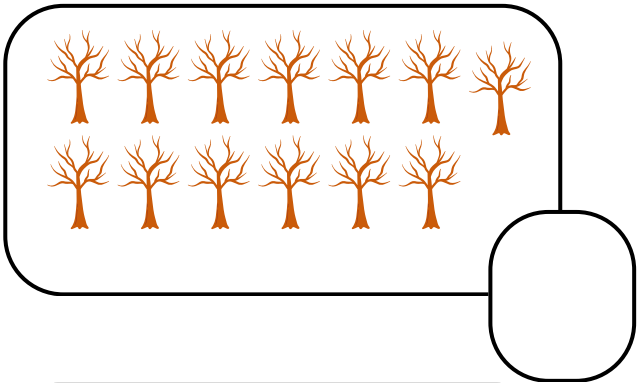

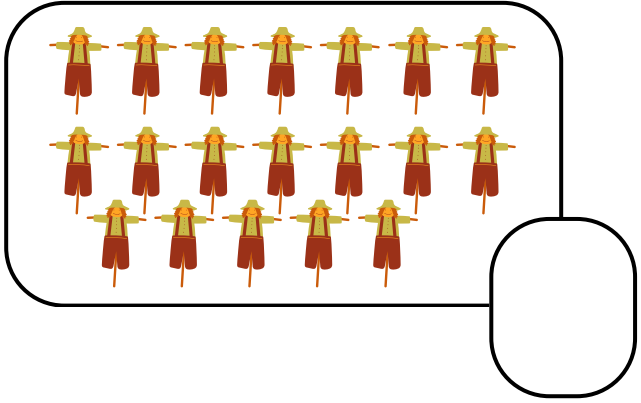

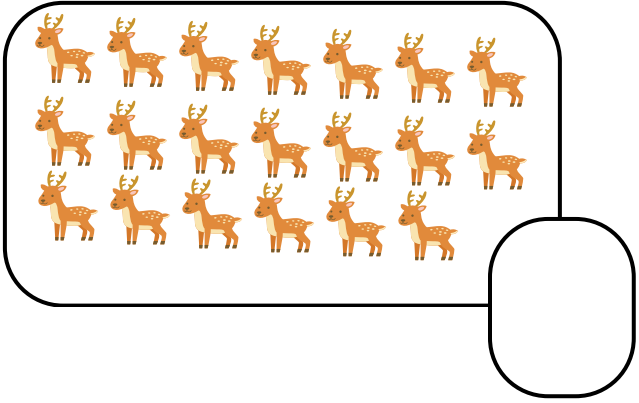

Before counting: Circle the group you think has the most items.
Then count.

DID YOU CIRCLE THE CORRECT GROUP? YES / NO

NOW CROSS OUT THE GROUP WITH THE LEAST ITEMS.