Grade 1 Measurement Worksheet

COMPARING LENGTHS USING INCHES

Measure the following objects and circle the longer object

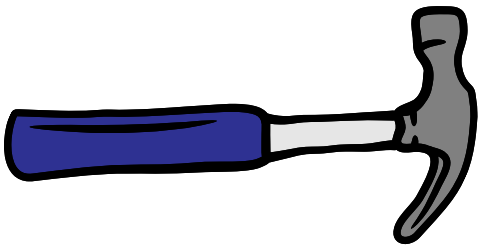

Length: _____ inches

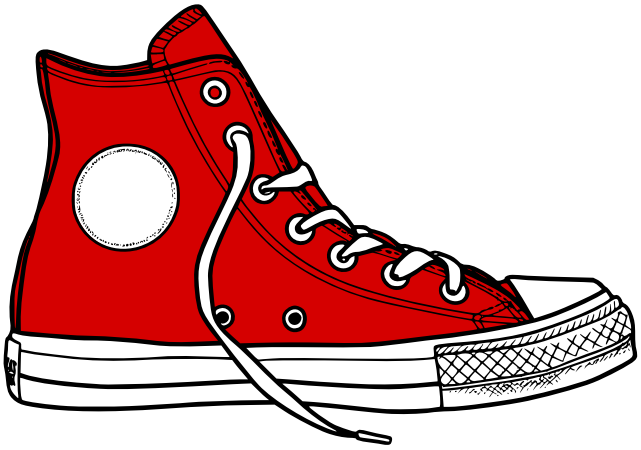

Length: _____ inches

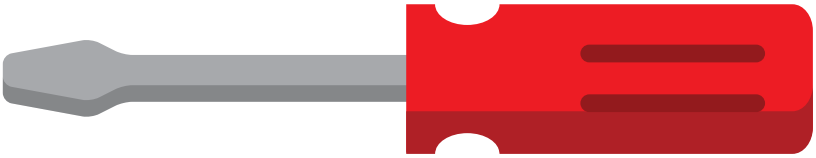

Length: _____ inches

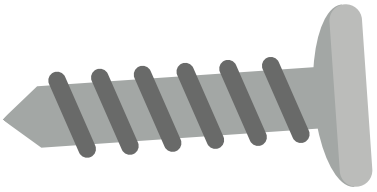

Length: _____ inches

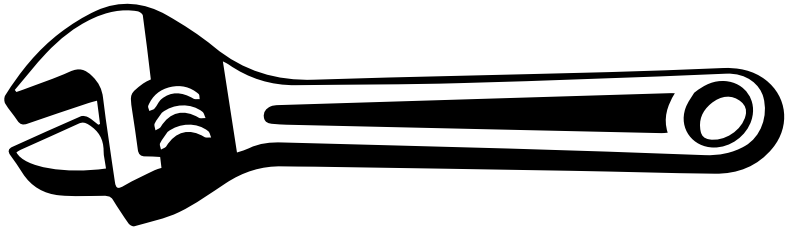

Length: _____ inches

Grade 1 Measurement Worksheet

COMPARING LENGTHS USING INCHES

Measure the following objects and circle the longer object.

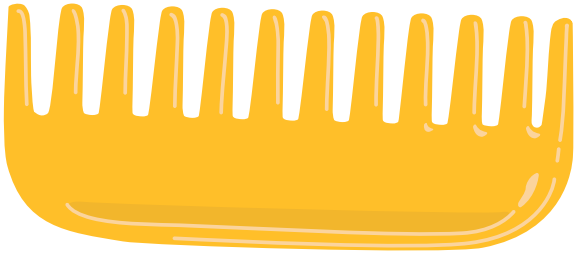

Length: _____ inches

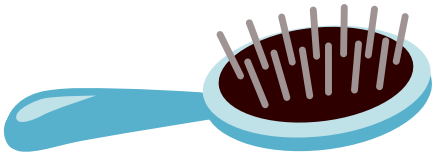

Length: _____ inches

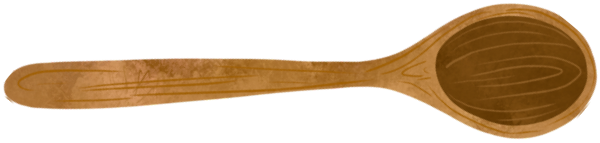

Length: _____ inches

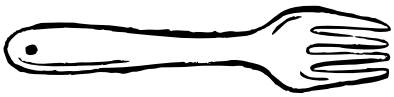

Length: _____ inches

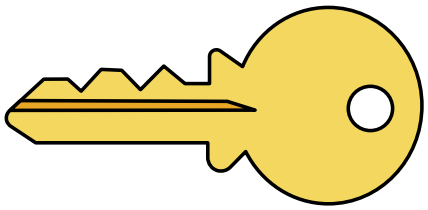

Length: _____ inches