Grade 2 Fractions Worksheet

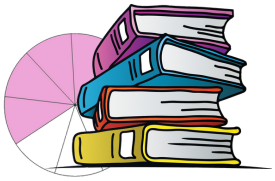

Compare fractions (parts of a set)

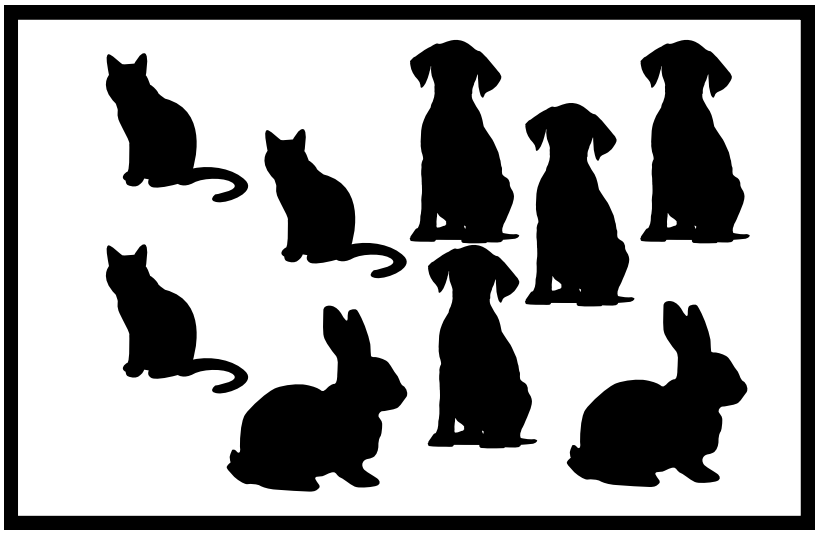

What fraction of the animals are rabbits? _____

What fraction of the animals are cats? _____

Which fraction is greater?

_____

What fraction of the utensils are knives? _____

What fraction of the utensils are spoons? _____

Which fraction is smaller?

_____

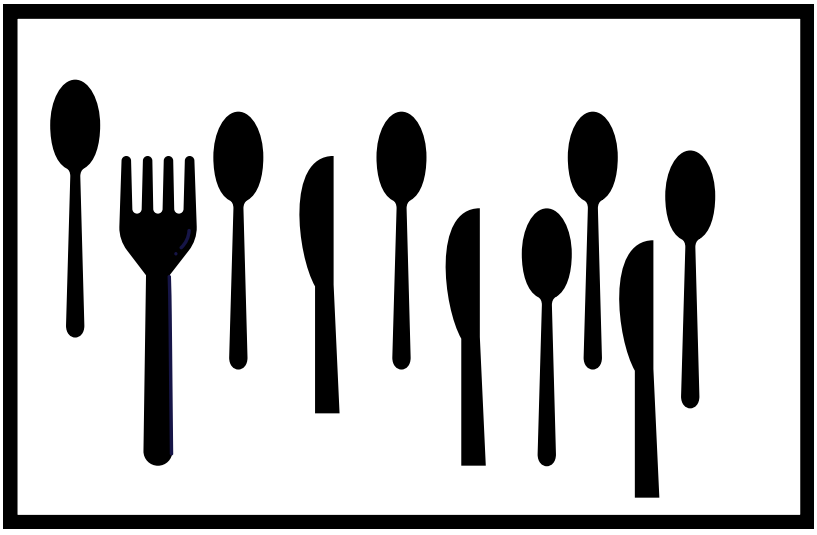

Grade 2 Fractions Worksheet

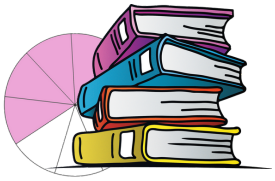

Compare fractions (parts of a set)

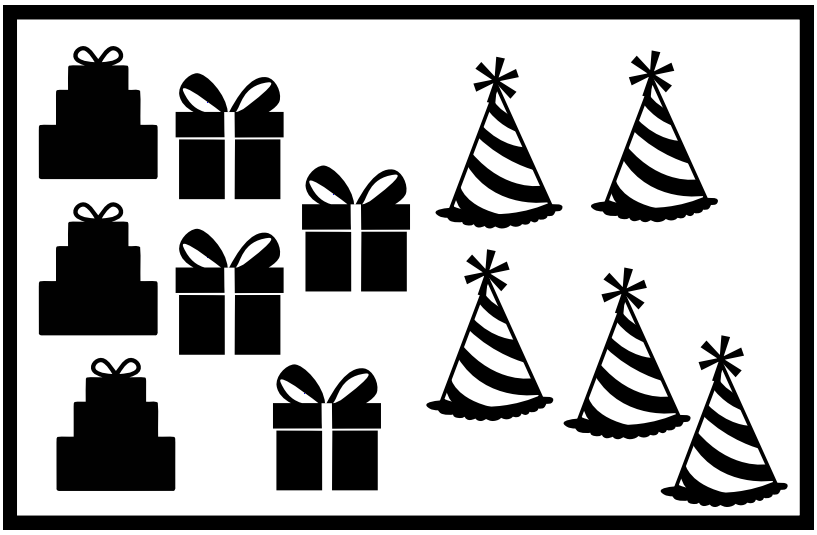

What fraction of the group are cakes? _____

What fraction of the group are hats? _____

Which fraction is greater?

_____

What fraction of the above are trucks? _____

What fraction of the above are planes? _____

Which fraction is greater?

_____

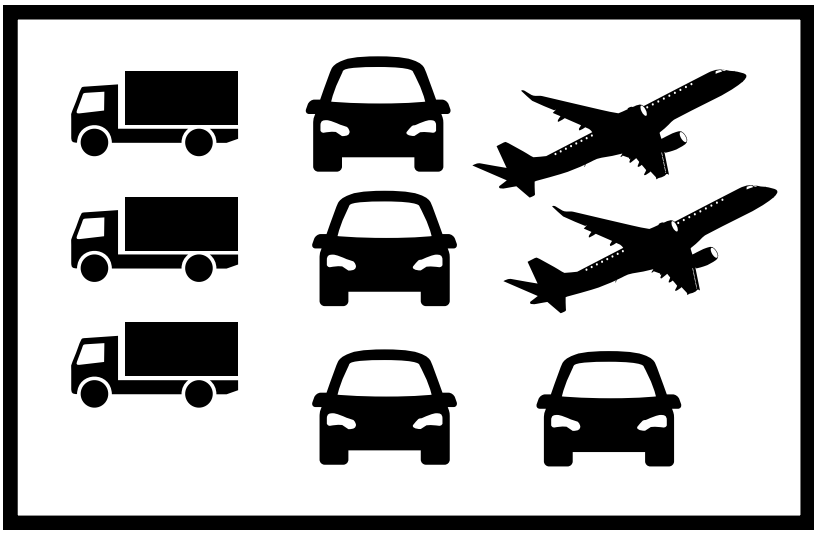

Grade 2 Fractions Worksheet

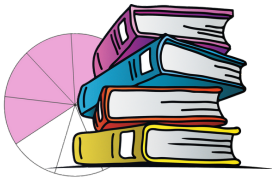

Compare fractions (parts of a set)

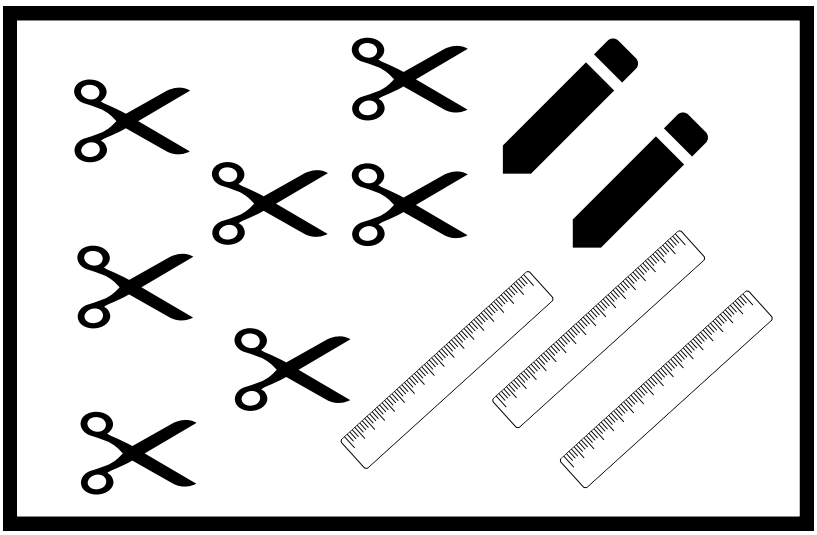

What fraction of the above are scissors? _____

What fraction of the above are rulers? _____

Which fraction is smaller?

_____

What fraction of the group are leaves? _____

What fraction of the group are trees? _____

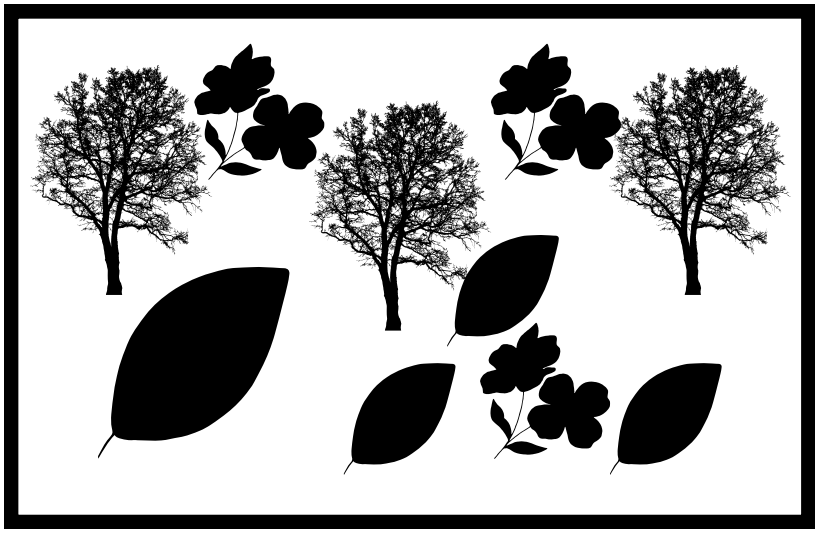

Which fraction is greater?

_____