Grade 1 Counting Worksheet

COUNTING AND WRITING NUMBERS (1-10)

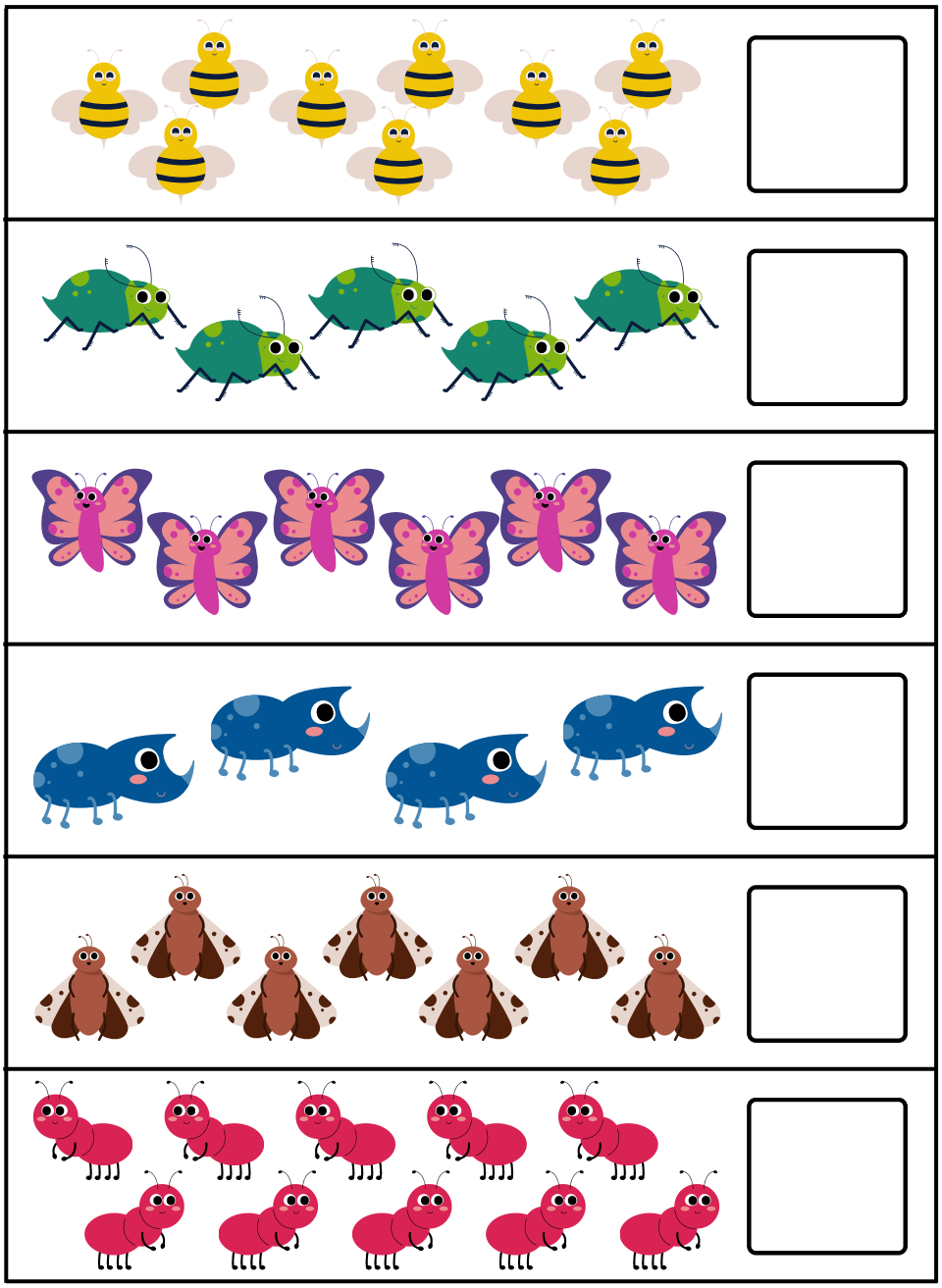

Count the bugs and write the numbers (1-10) in the boxes.

Grade 1 Counting Worksheet

COUNTING AND WRITING NUMBERS (1-10)

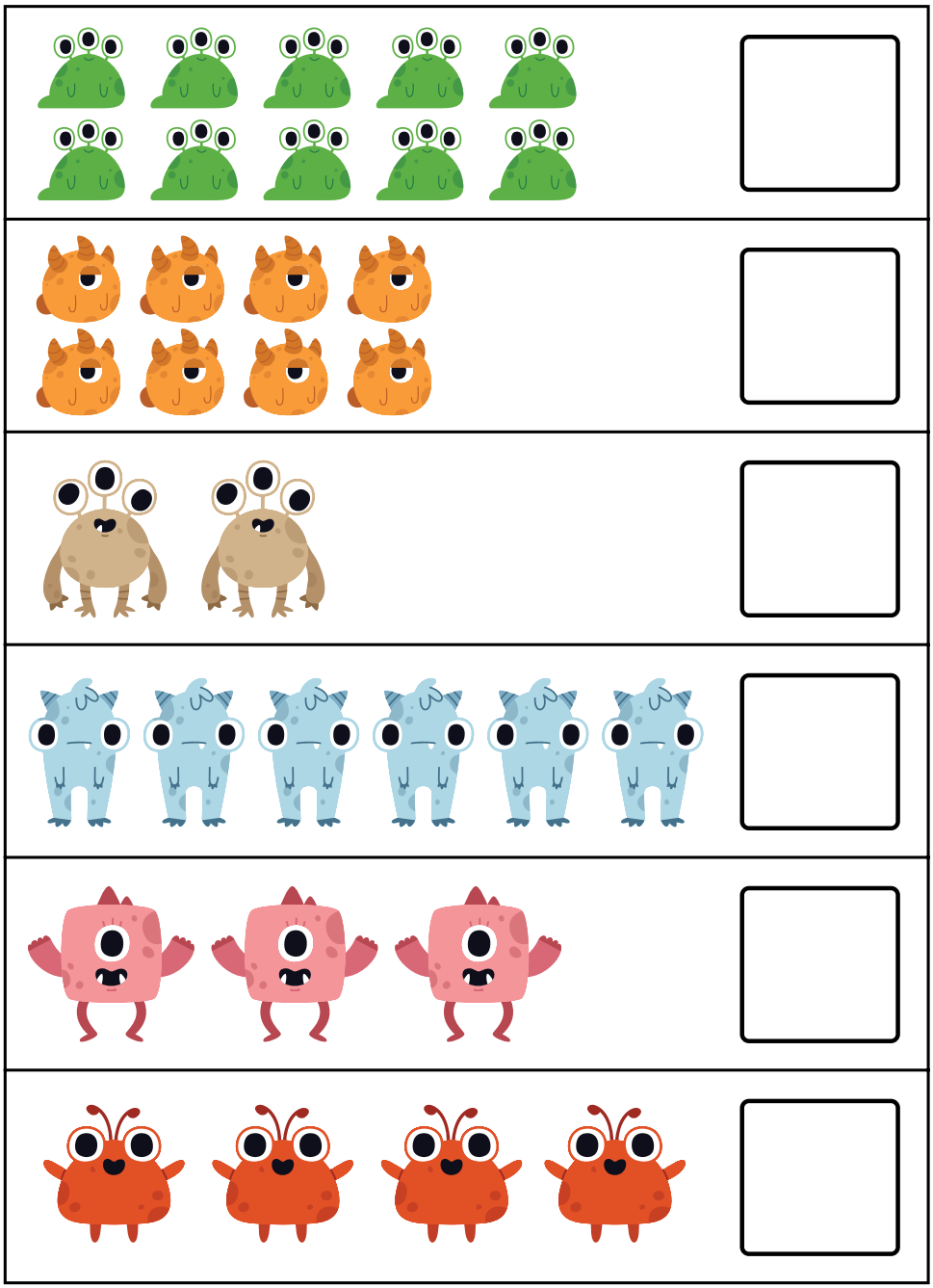

Count the monsters and write the numbers (1-10) in the boxes.

Grade 1 Counting Worksheet

COUNTING AND WRITING NUMBERS (1-10)

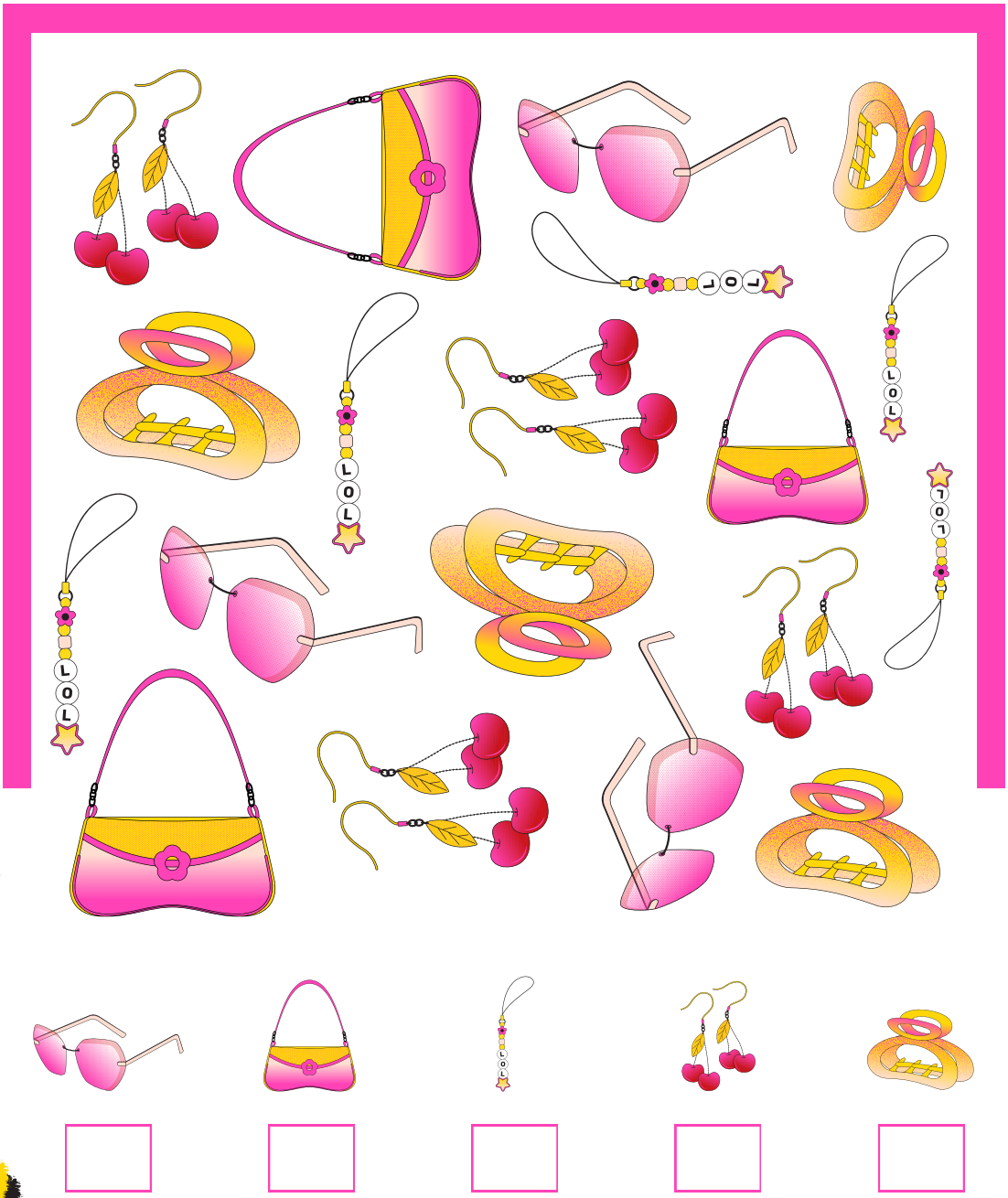

How many objects are there below?

Grade 1 Numbers & Counting Worksheet

COUNTING OBJECTS (NUMBERS 1-10)

Circle the correct number of objects.

CIRCLE 6 MONKEYS.

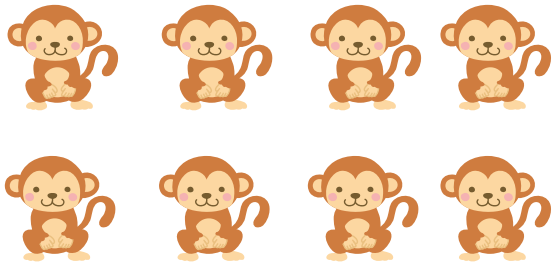

CIRCLE 4 LOINS.

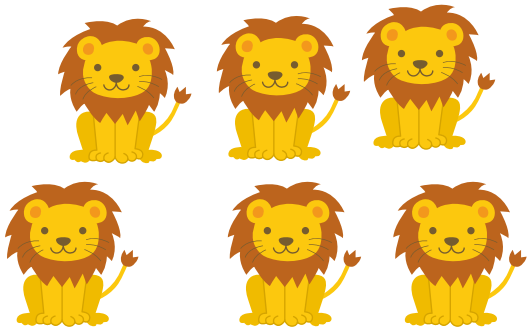

CIRCLE 8 GOATS.

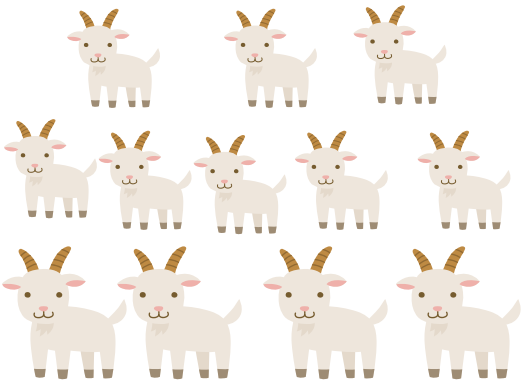

CIRCLE 2 DEARS.

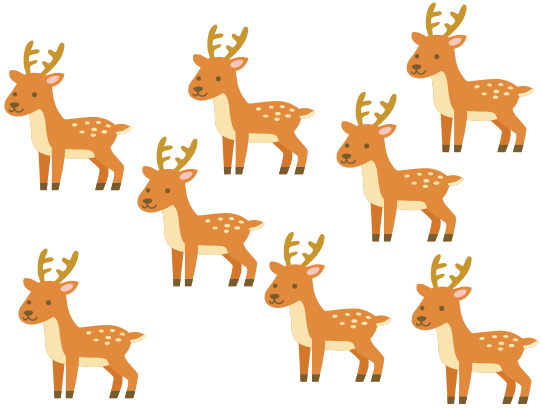

CIRCLE 5 MOUSE.

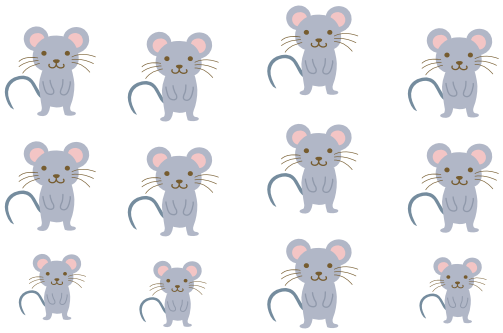

CIRCLE 9 FOX.

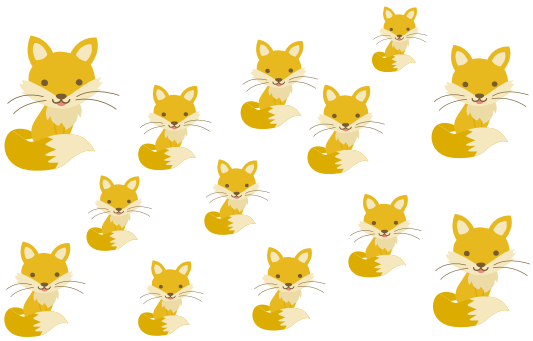

Grade 1 Numbers & Counting Worksheet

COUNTING OBJECTS (NUMBERS 1-10)

Circle the correct number of objects.

CIRCLE 6 MONKEYS.

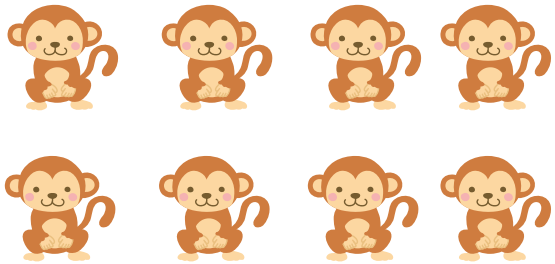

CIRCLE 7 LOINS.

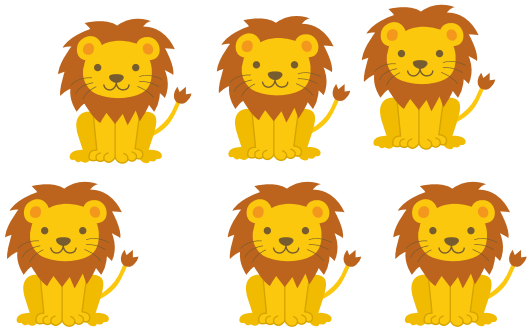

CIRCLE 7 GOATS.

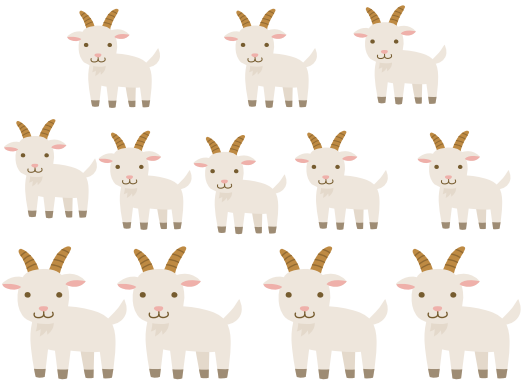

CIRCLE 2 DEARS.

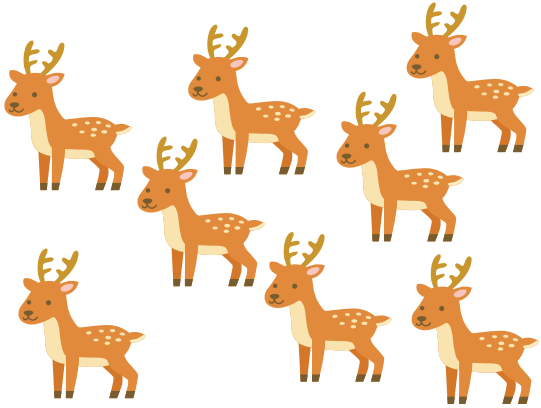

CIRCLE 10 MOUSE.

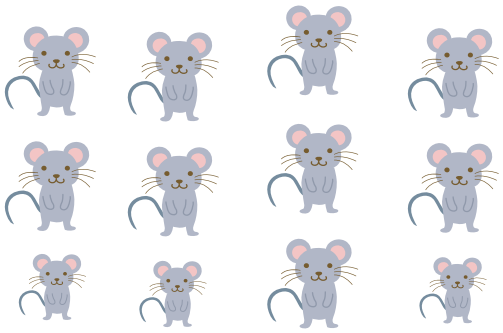

CIRCLE 5 FOX.

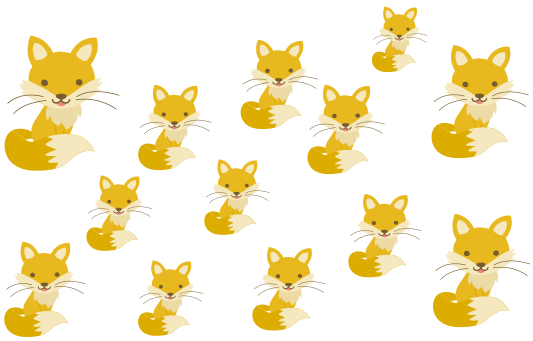

Grade 1 Numbers & Counting Worksheet

COUNTING OBJECTS (NUMBERS 1-10)

Circle the correct number of objects.

CIRCLE 13 MONKEYS.

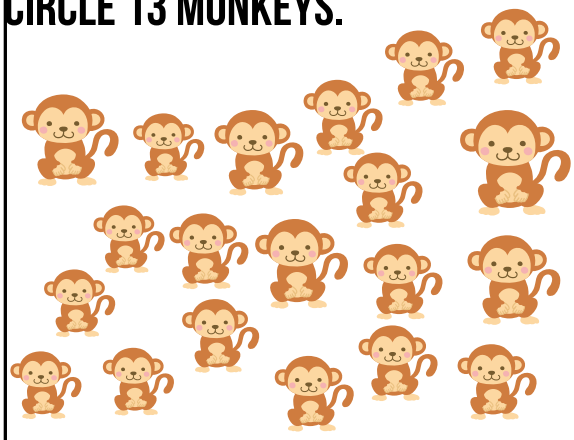

CIRCLE 11 LOINS.

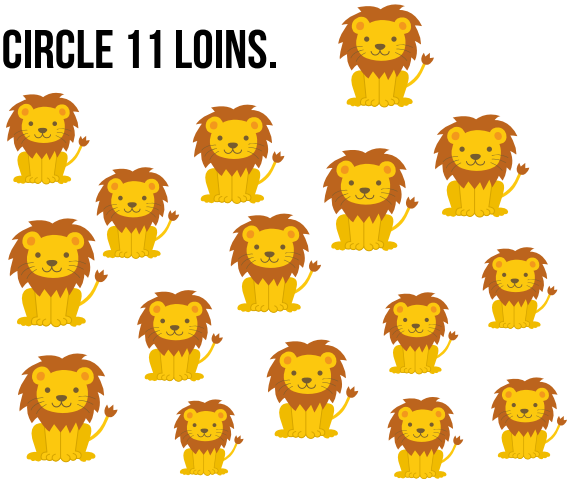

CIRCLE 19 GOATS.

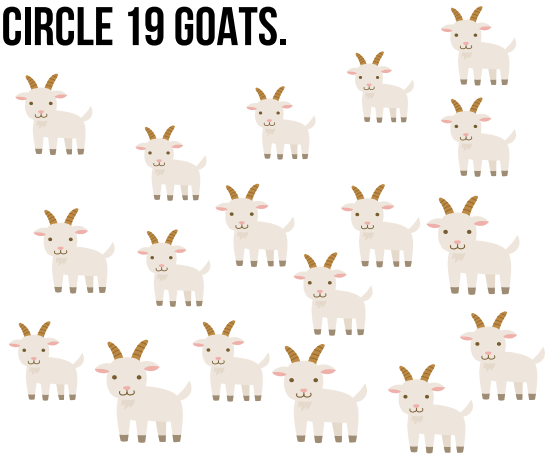

CIRCLE 9 DEARS.

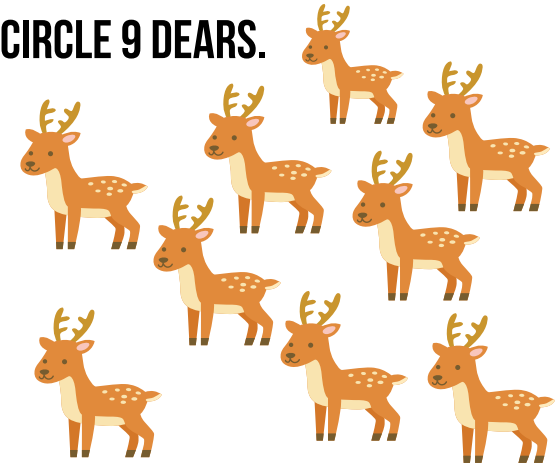

CIRCLE 12 MOUSE.

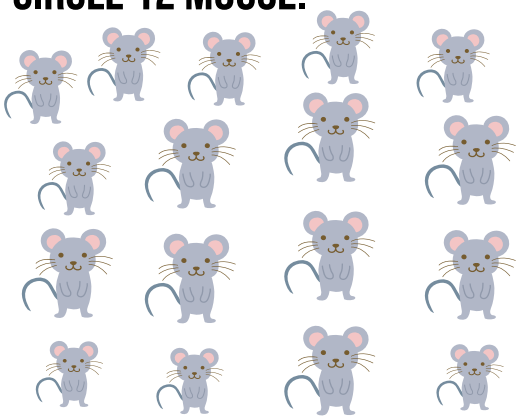

CIRCLE 17 FOX.

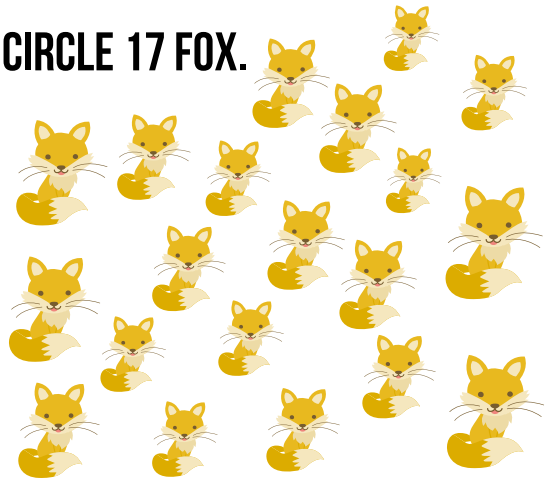