Grade 1 Addition Worksheet

Adding Pictures (sum up to 20)

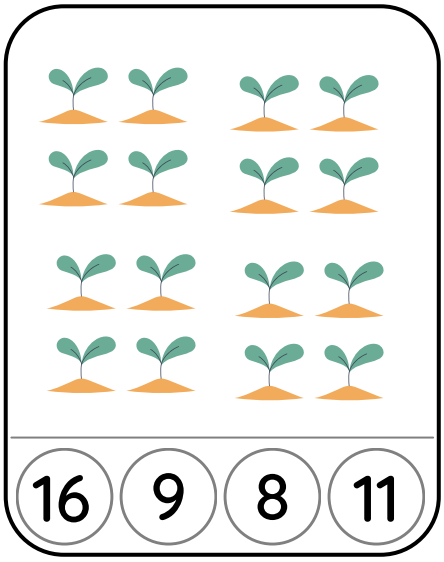

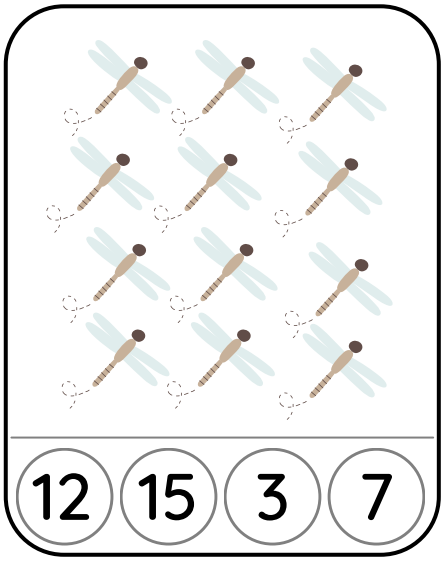

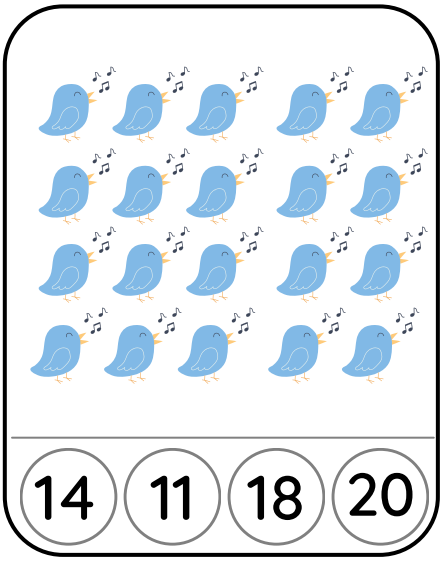

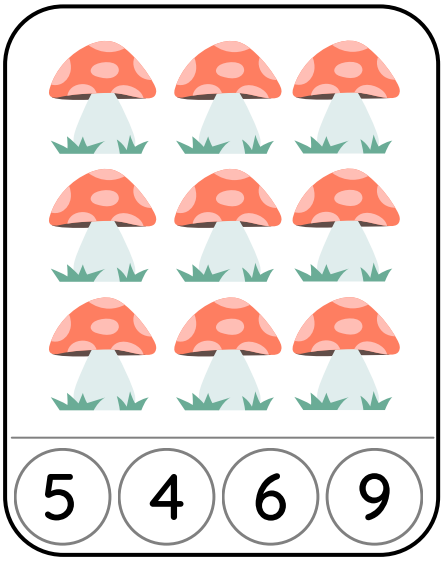

How many elements do you count?

Grade 1 Addition Worksheet

Adding Pictures (sum up to 20)

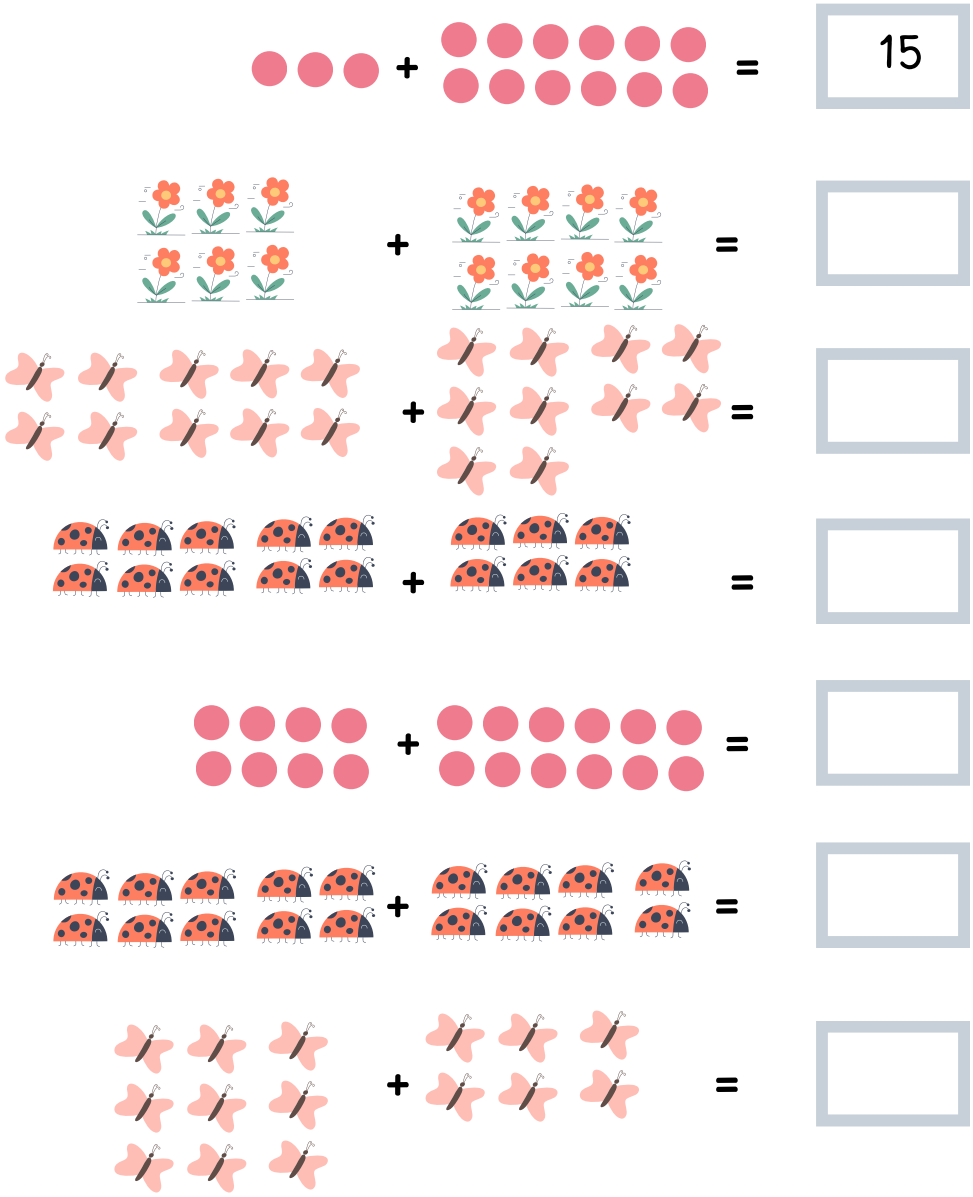