Grade 1 Addition Worksheet

Adding Pictures (sum up to 10)

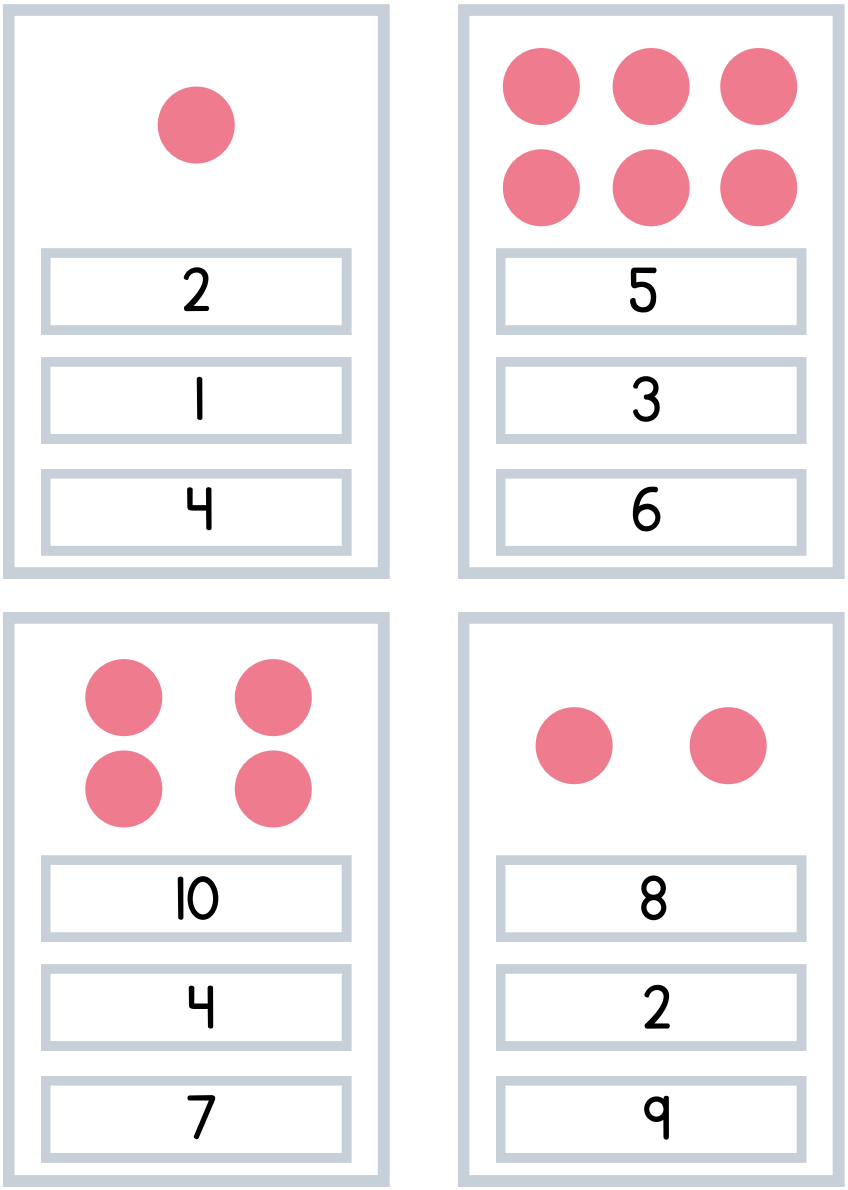

Count the dots and color the box of the correct answer.

Grade 1 Addition Worksheet

Adding Pictures (sum up to 10)

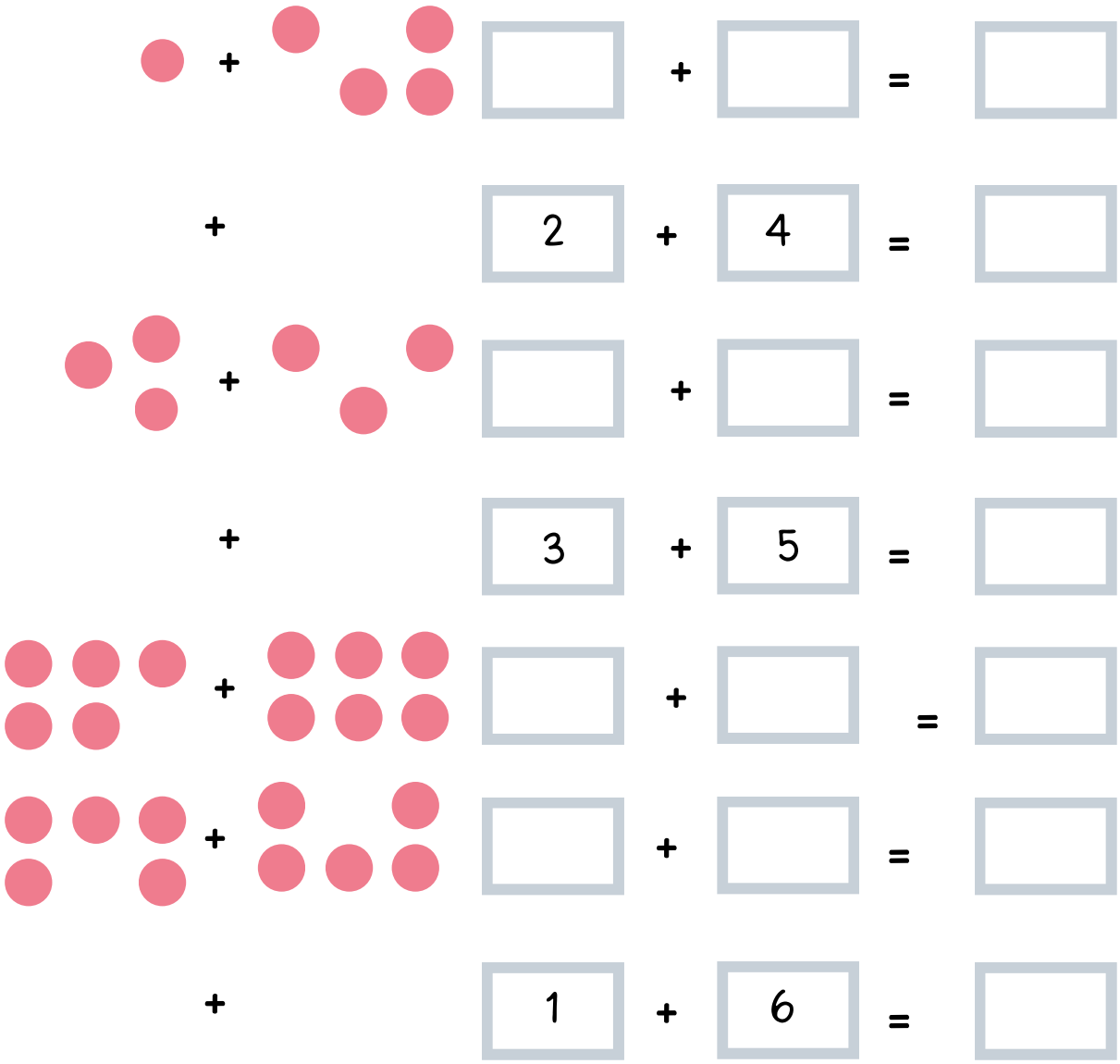

Count the dots and color the box of the correct answer.

Grade 1 Addition Worksheet

Adding Pictures (sum up to 10)

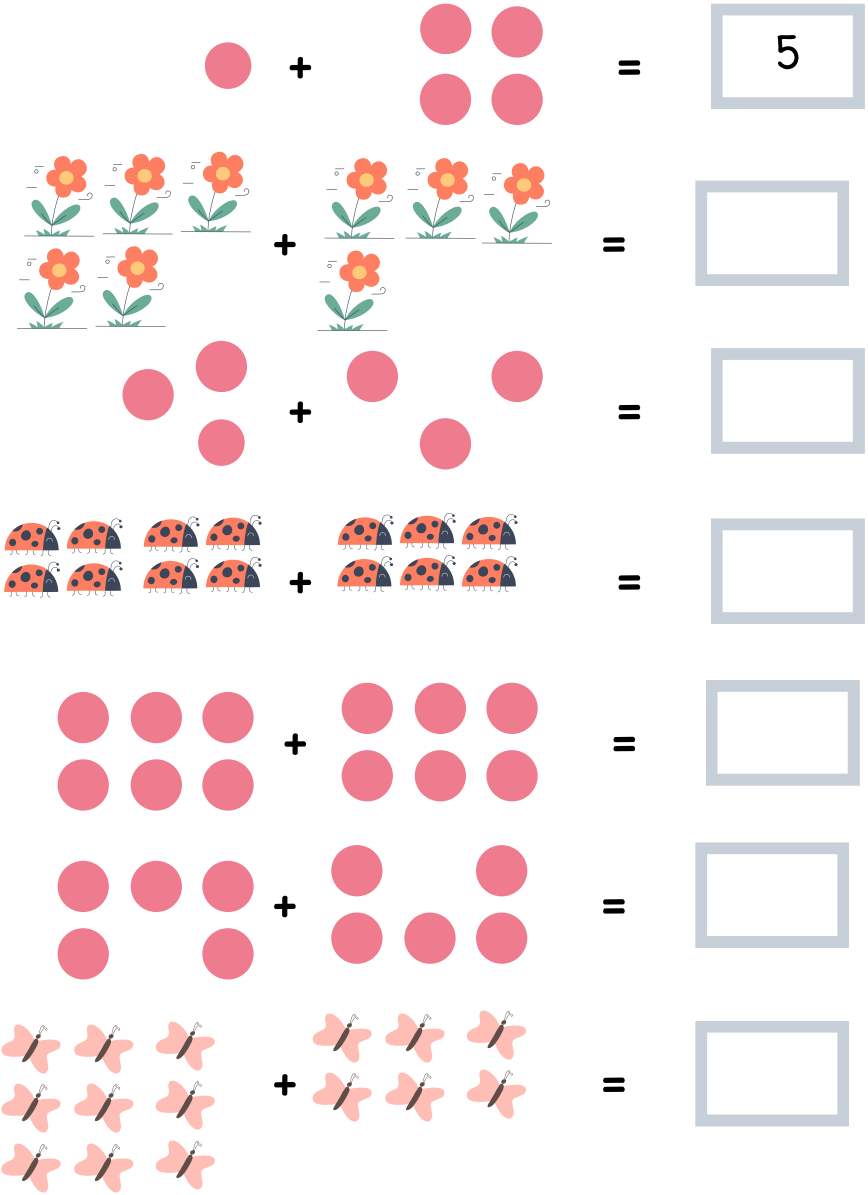

Grade 1 Addition Worksheet

Adding Pictures (sum up to 10)

How many elements do you count?

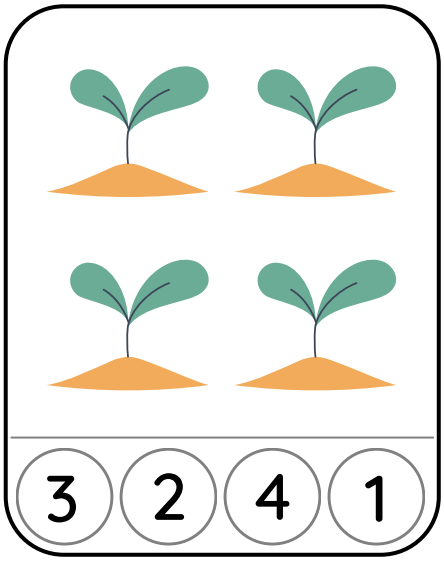

3 2 4 1

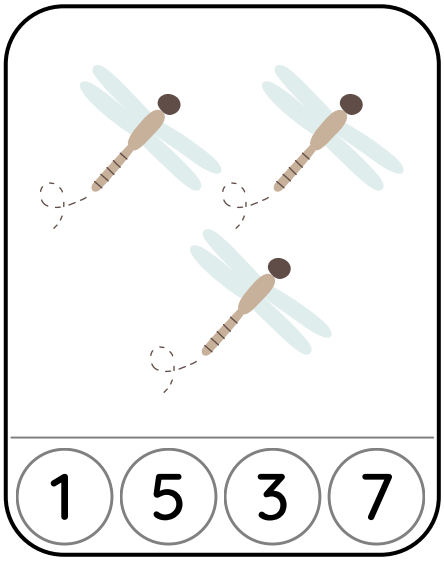

1 5 3 7

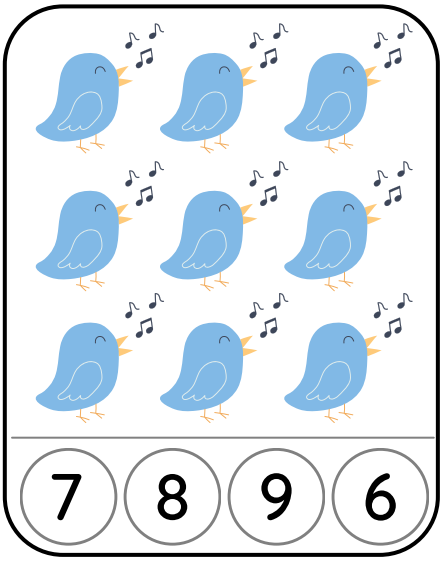

7 8 9 6

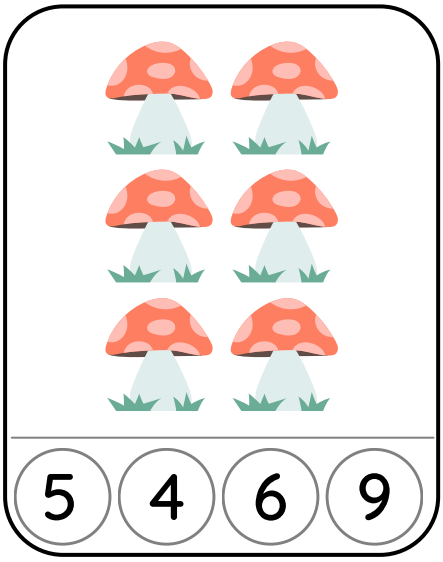

5 4 6 9